SAN

Name : _____ _____ ( )

Class : Primary 2_____

CHIJ ST NICHOLAS GIRLS' SCHOOL

Primary 2

Second Semestral Assessment – 2004

Mathematics

27th October 2004

Score : ____ / 100

Class (Highest Score) :		Level (Highest Score) :	
Class Average :		Level Average :	

Duration of Paper : 1 h 30 min

www.misskoh.com

32

Do not open the booklet until you are told to do so

Follow all instructions carefully

Section A (40 x 2 marks)

Write your answer in the blanks provided.

1. Write 7 hundreds 12 tens 10 ones as a numeral. _____

2. Complete the number pattern:

   0, 1, 3, _____, _____, 15, 21

3. The value of the digit 4 in 941 is _____.

4. Write down the **smallest** 3-digit number that can be formed using 9, 4 and 0. _____

5. 117 is _____ less than 349.

6. 2 hundreds + 2 ones + 9 tens = _____

Fill in the blanks for questions 7(a) and 7(b).

7(a)

```
  5 0 7
- 2 5 8
-------
-------
```

7(b)

```
  1 4 5
  3 0 [ ]
+   8 9
-------
-------
```

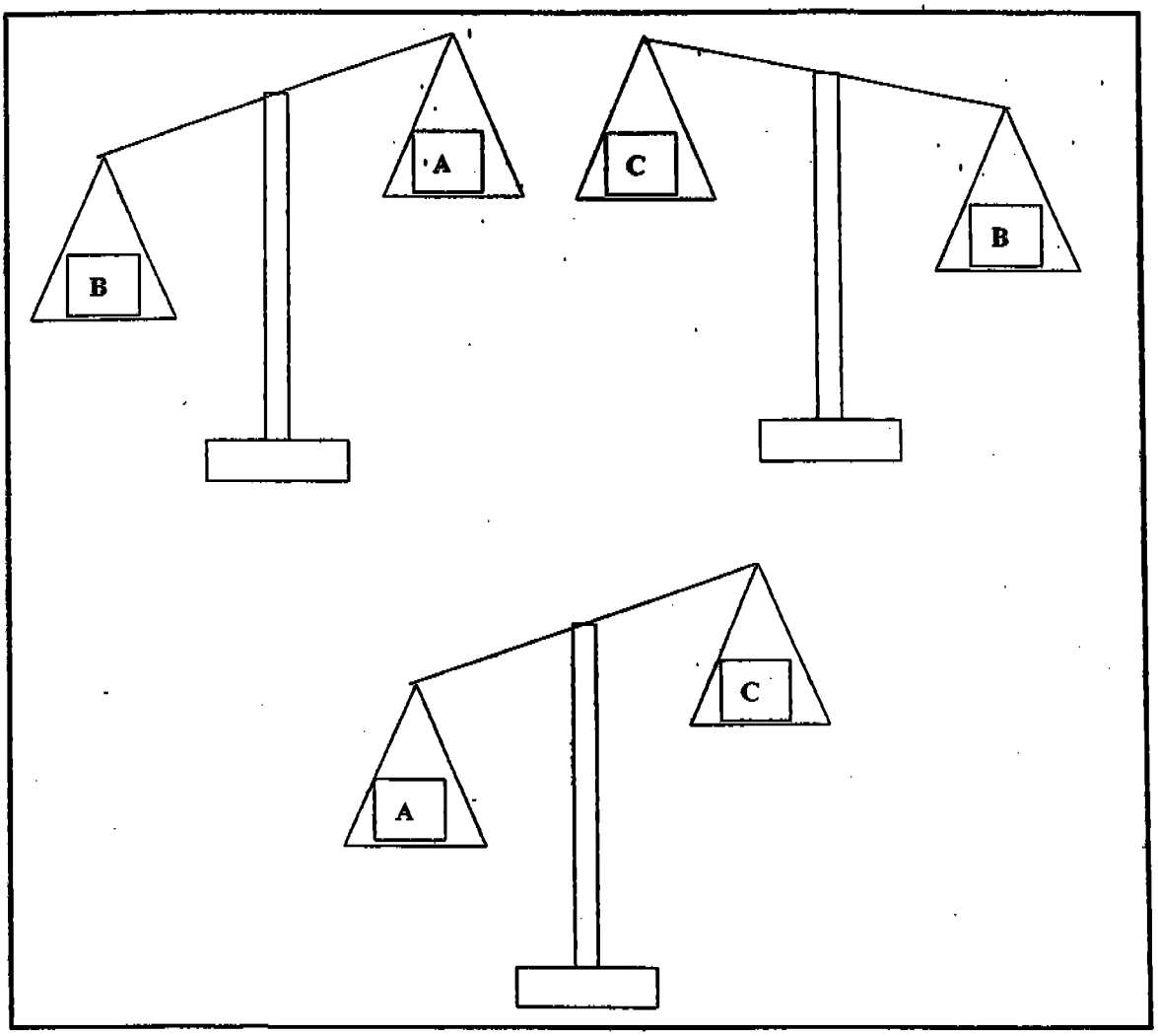

Study the diagrams in the box carefully and answer questions 8 and 9.

8. Object _____ is the heaviest.

9. Object _____ is the lightest.

10. The total mass of 2 apples and 1 orange is 120 g. The mass of each apple is 30 g. What is the mass of the orange?

The mass of the orange is _____ g.

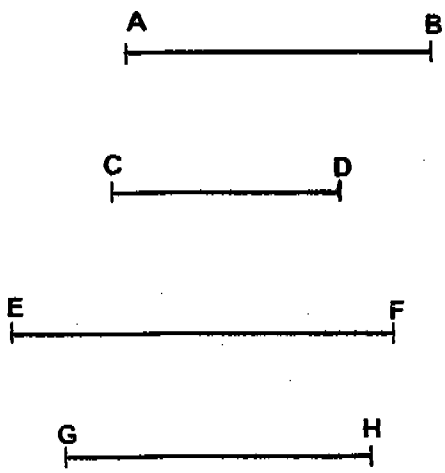

Measure the lines below with a ruler and answer questions 11-14.

11. Line AB is _____ cm long.

12. Line _____ and Line _____ are of the same length.

13. Line CD is _____ cm shorter than Line AB.

14. Line _____ is the longest.

35

15. Study the table.

Object	Length
Mathematics Textbook	26 cm
Class notice board	3 m
Teacher's desk	100 cm
Blackboard	85 cm

Which 2 objects measure less than 1 m each? Find the total length.

They are _____ and _____.

The total length is _____cm .

16. Ring the stars to show groups of 4 and fill in the blanks.

★ ★ ★ ★ ★ ★ ★ ★ ★ ★

★ ★ ★ ★ ★ ★ ★ ★ ★ ★

_____ ÷ _____ = _____

17. Mrs Ong divided her class into groups of 3. There were 8 groups of pupils. How many pupils are there in her class?

There are _____ pupils in her class.

18. Jack will be celebrating his birthday in 2 weeks' time. How many days are there to his birthday?

There are _____ days to his birthday.

19. Daphne and her 2 sisters each eats 3 apples every day. How many apples will they eat altogether in a week?

They will eat _____ apples altogether in a week.

20. There are _____ fives in 50.

21. How many tens are there altogether in 456? _____

37

22. □ - ○ = 50

○ + ○ = 20

What is the value of □ + ○ + ○ ?

The value is _____ _____.

23.

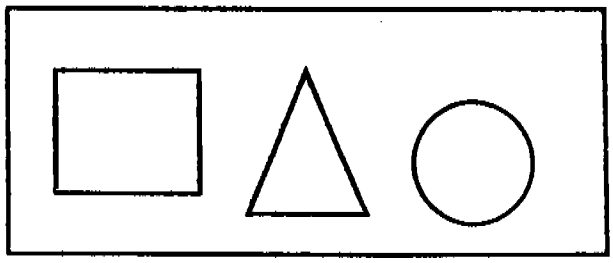

The box shown below contains 3 shapes.

(a) There will altogether be _____ shapes in 8 such boxes.

(b) How many more shapes must you put into each of the 8 boxes so that the total number of shapes is 40?

I must put in _____ more shapes.

24.

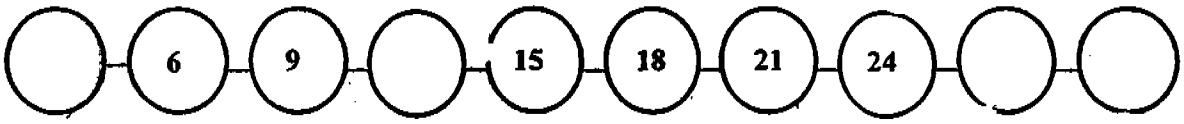

Fill in the correct answers in the circles.

25. Write $14.50 in words

_____

26. $10 = _____ ¢ + $5.45

27. Vera saves $4.50 and Minah saves $0.60 less than Vera. How much does Minah save?

Minah saves $_____.

39

28. Danny has $15 with him and he is going to buy 2 items from Uncle Gopal's shop. In the box below, circle any <u>2 items</u> which Danny can buy.

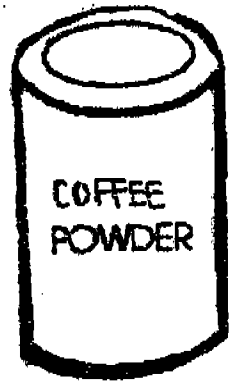

$7.55

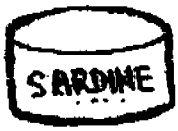

$3.05

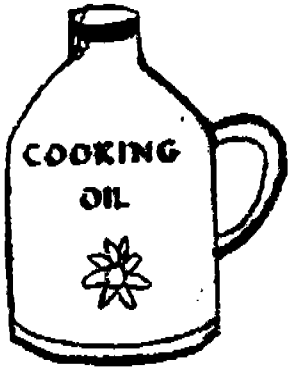

$8.76

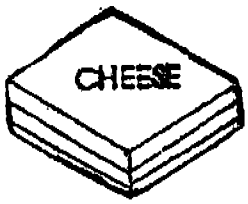

$4.43

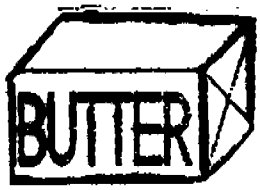

$2.99

29.

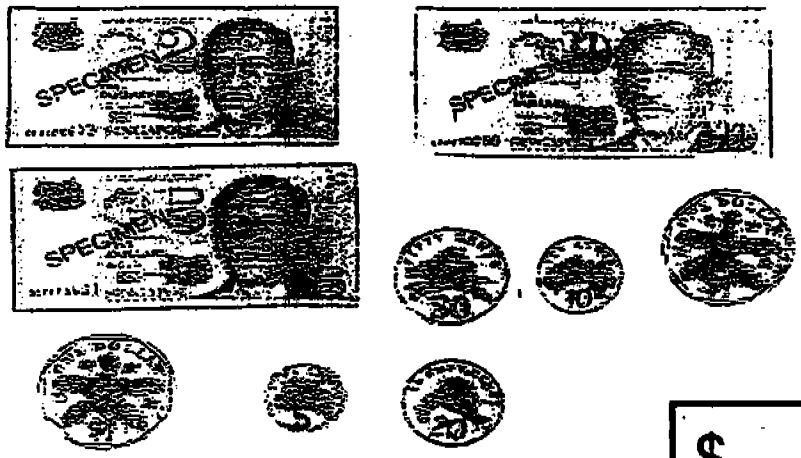

Count the total amount of money. Write the answer in the box.

$

30.

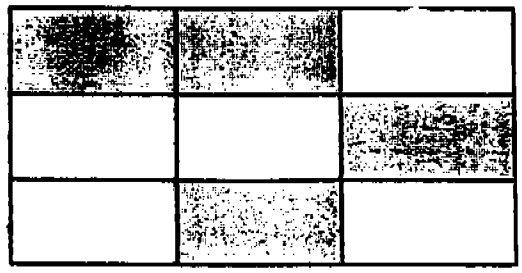

(a) Look at the figure below.

What fraction of the figure is **unshaded**? _____

(b) Write the correct answer in the blank below.

If [ ][ ][ ] is 1 whole, then [ ][ ] is ____ _____.

31. Arrange these fractions from the greatest to the smallest.

$$\frac{1}{4}, \frac{1}{5}, \frac{1}{2}, \frac{1}{8}$$

_____, _____, _____, _____

32.

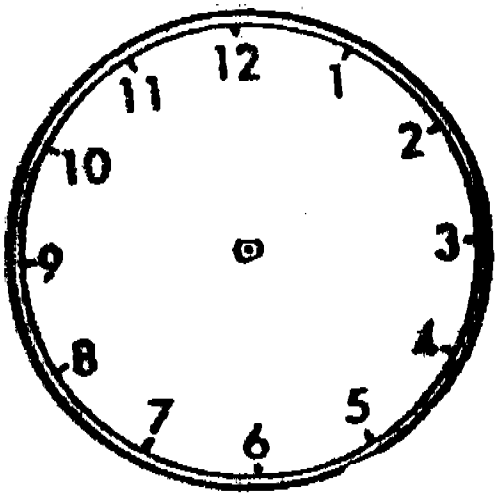

Draw in the missing hands to show the time.

5.55

33.

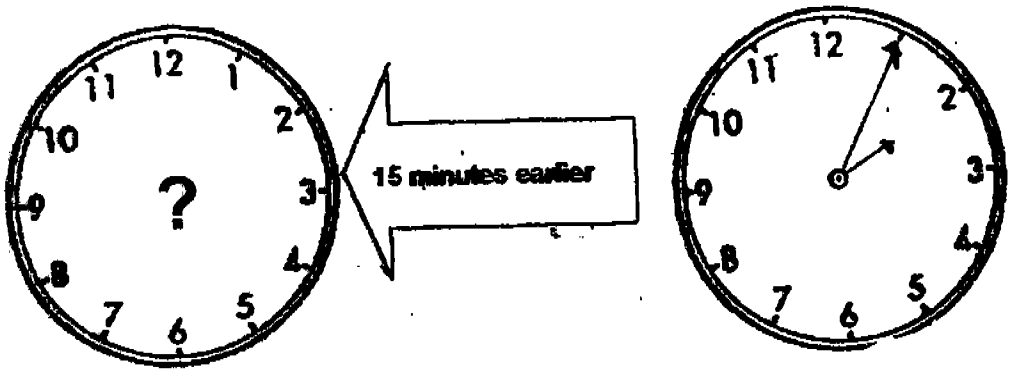

Fill in the blank with the correct time.

_____

Study the diagrams and answer questions 34(a) and 34(b).

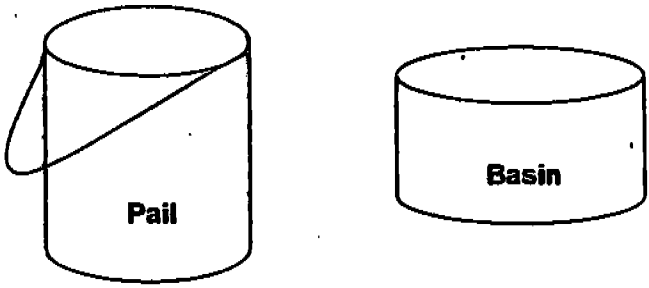

The pail can hold 2 basins of water.

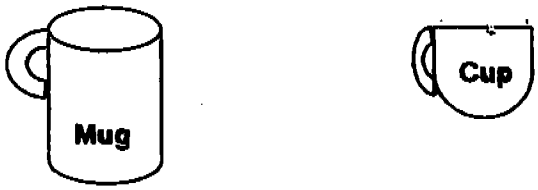

The mug can hold 2 cups of water.

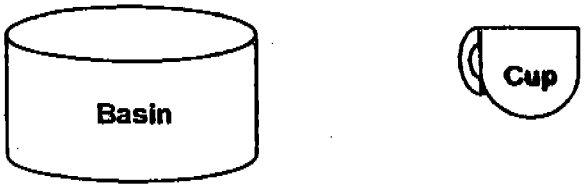

The basin can hold 5 cups of water.

34. (a) The pail can hold _____ cups of water.

34. (b) The _____ can hold the **least** number of cups of water.

44

35.

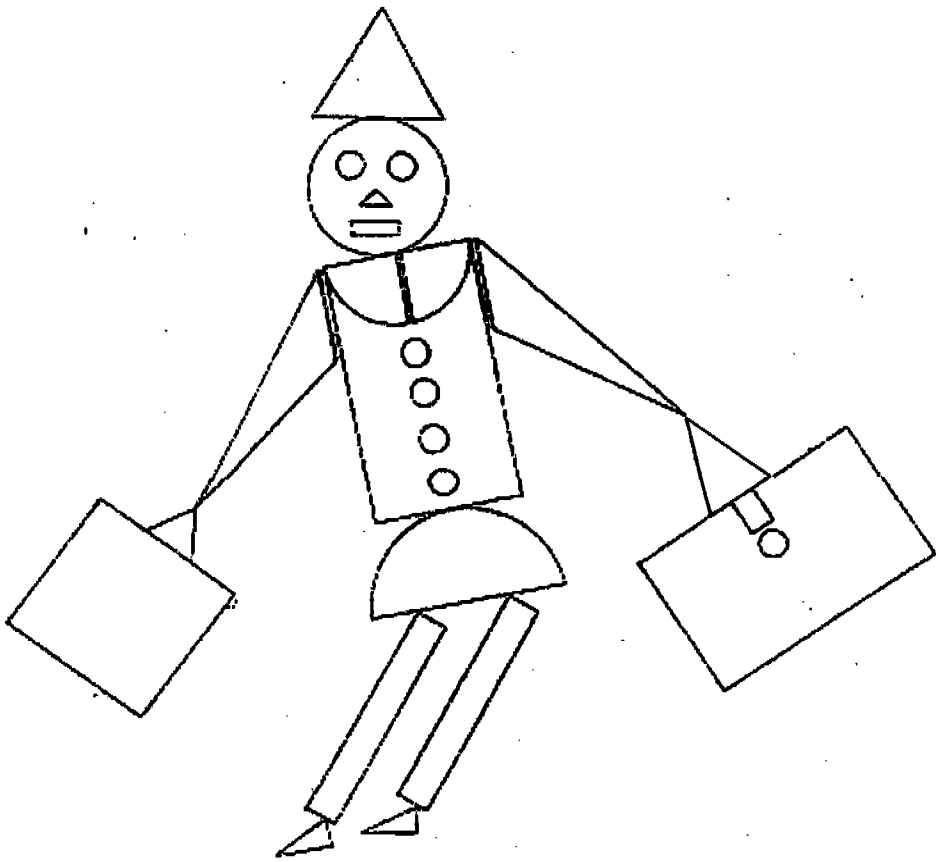

Study the picture and fill in each blank with the correct answer.

(a) There are ___ _____ quarter circles.

(b) There are _____ rectangles.

(c) There are _____ fewer semicircles than circles.

36. Colour the 2 shapes that come next in the pattern.

(a)

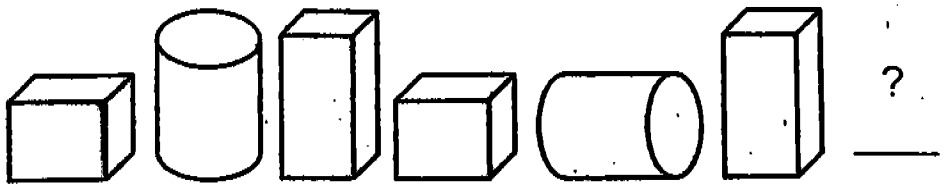

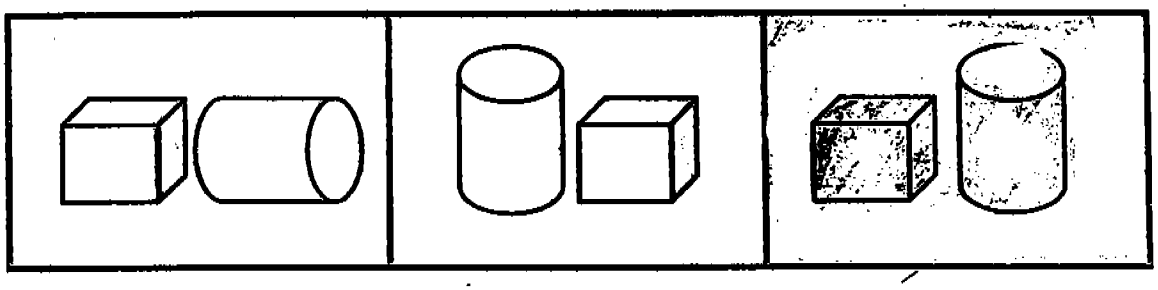

(b)

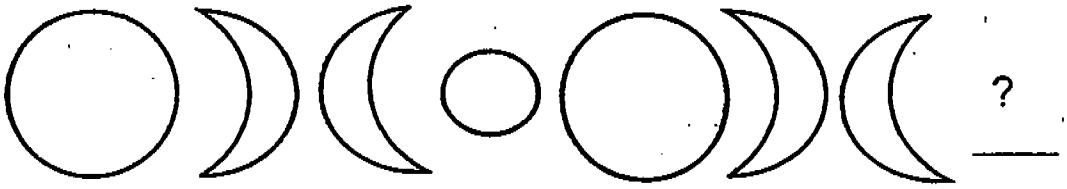

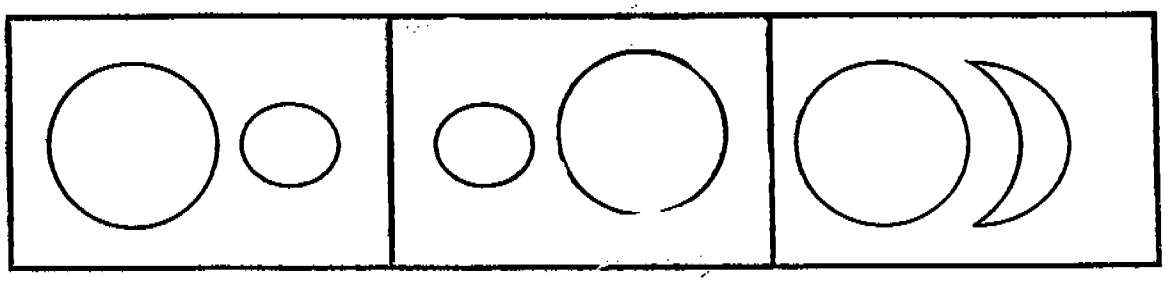

37.

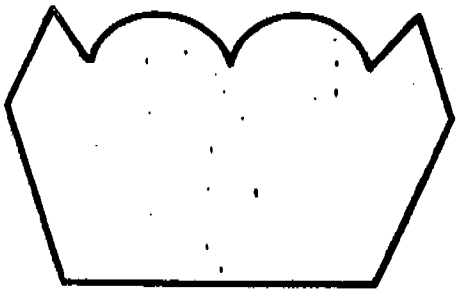

The figure above has _____ more straight lines than curved lines.

Study the graph below. Then use it to fill in the blanks for questions 38 to 40.

Miss Tan's bookstore

Monday	☐
Tuesday	☐☐☐☐☐☐☐
Wednesday	☐☐
Thursday	☐☐☐☐☐
Friday	☐☐☐☐
Saturday	☐☐☐
Each ☐ stands for 3 notepads sold.	

38. 9 notepads were sold on _____.

39. Miss Tan sold _____ notepads less on Thursday than on Tuesday.

40. If each notepad costs $2, what is the total cost of notepads sold on Wednesday?

The total cost is $_____.

Section B (5 x 4 marks)

Show your **working** clearly in the space provided.

41. Mrs Cher gave Trini a $10 note to buy a photograph album and a mug. Trini received a change of $5.65 from the cashier. If the mug cost $1.30, how much did the photograph album cost?

The photograph album cost $_____.

42. Andrea and Dolly have a total mass of 83 kg. Dolly's mass is 39 kg. How much heavier is Andrea than Dolly?

Andrea is _____ kg heavier than Dolly.

49

43. For every 3 pairs of shoes sold, Uncle Bob would give away 2 pairs of socks. If Uncle Bob sold 12 pairs of shoes, how many pairsof socks did he give away?

He gave away _____ pairs of socks.

44. There are 2 groups of girls in a mini bus. Each group has 4 girls. How many girls are there in 4 such mini buses?

There are _____ girls in 4 such mini buses.

45. Ahmad filled up a tank with 50 litres of water. He used up 14 litres of the water and poured the remaining water into 4 pails equally. What was the volume of water in each pail?

The volume of water in each pail was _____ litres.

End of Paper

Have you checked your work?

SA2

CHIJ ST NICHOLAS GIRLS' SCHOOL

P2 MATHEMATICS SA2 (2004)

Date 27-10-04

SECTION A

1) 830
2) 6, 10
3) 40
4) 409
5) 232
6) 292
7) a) 249 b) 309
8) B
9) C
10) 60 g
11) 4 cm
12) Line AB and Line GH
13) 1 cm
14) EF
15) They are Mathematics text book and Blackboard
The total length is 111cm

16) 20 ÷ 4 = 5
17) 24 pupils
18) 14 days
19) 63 apples
20) 10
21) 45
22) 60 - 10 = 50 80
10 + 10 = 20
60 + 10 + 10

23) a) 24
b) 2 more Shapes

24) 3 - 6 - 9 - 12 - 15 - 18 - 21 - 24 - 27 - 30

25) fourteen dollars and fifty cents.

26) 455 ¢

28) CHEESE and cooking oil

29) $ 19.85

31) 1/2, 1/4, 1/5, 1/8

32) 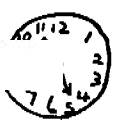

33) 1.50

34) a) 10 b) mug

35 a) 2 b) 6 c) 7

36) a) 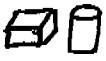
b)

37) 5 more

38) Saturday

39) 6

40) $12

41) $ 3.05

42) 5 Kg

43) 8 pair of sock

44) 32 girls

45) 9 litres

www.misskoh.com