StudentBounty.com

DIRECTORATE FOR QUALITY AND STANDARDS IN EDUCATION
Department for Curriculum Management and eLearning
Educational Assessment Unit
Annual Examinations for Secondary Schools 2011

FORM 1 **INTEGRATED SCIENCE** **TIME: 1h 30min**

Name: _____ **Class:** _____

ANSWER ALL QUESTIONS

1. This question is about experiments and safety in science.

   a. Write down TWO safety rules which are important in a science laboratory.

   _____

   _____

   (4 marks)

   b.

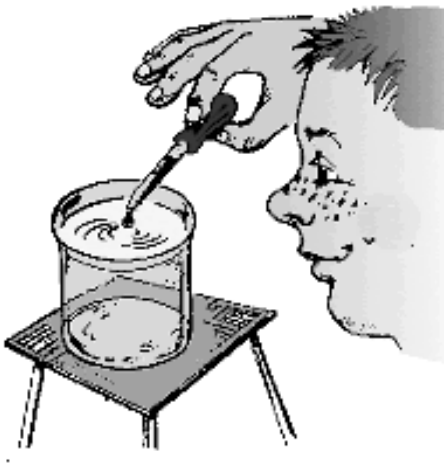

Read the information and answer the questions below:

   Steve is heating 100cm^3 of water in a beaker. When the temperature of the water is 50^{0}C, Steve adds a few drops of food colouring to the water. The water becomes green.

   (i) Copy ONE sentence which shows the result of this experiment.

   _____

   _____

   (1 mark)

   (ii) Write down the names of FOUR pieces of science apparatus you see in the picture.

   _____ _____

   _____ _____

   (4 marks)

   (iii) Write down the names of any TWO other pieces of science apparatus required for this experiment but not shown in the picture.

   _____ _____

   (4 marks)

www.StudentBounty.com
Homework Help & Pastpapers

2.

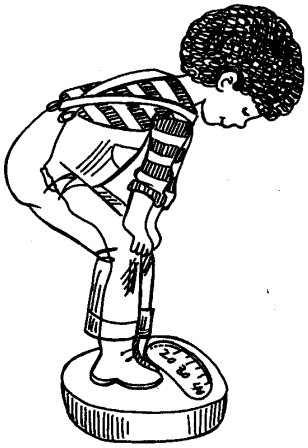

Marie and Jake were taking some measurements. By mistake Jake mixed his readings. Draw lines to match the two columns.

Measuring…	**Results**
The mass of a 12 year old student	155cm
The temperature of tap water	4.5kg
The length of the teacher's desk	4^0C
The mass of a school bag	15^0C
The temperature of cold water	48kg

(5 marks)

3. a. Look at the list of things. Sort them into TWO groups.

tree **Sun**
water **soil**
bird

Living things	**Non-living things**

(5 marks)

b. Animals are living things. Which THREE things do all animals do? Tick (✓) three boxes.

grow ☐ get rid of waste ☐ fly ☐
swim ☐ lay eggs ☐ move ☐

(3 marks)

c. Vertebrates are animals with a backbone. Underline the correct statement about each vertebrate group.

(i) Mammals are (WARM / COLD) blooded animals.

(ii) Reptiles are covered with (A DAMP SKIN / SCALES).

(iii) (ALL / MOST) birds can fly.

(iv) (FROGS / LIZARDS) are amphibians.

(v) Fish are (WARM / COLD) blooded animals.

(5 marks)

StudentBounty.com
www.StudentBounty.com
Homework Help & Pastpapers

StudentBounty.com

4. This question is about electrical circuits.

   a. In the table below draw the circuit symbols to show a bulb, a cell (battery) and a wire.

a bulb	a cell (battery)	a switch	a wire

(4 marks)

   b.

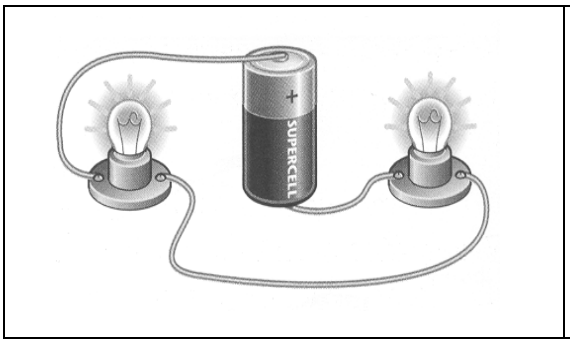

Use symbols to draw a circuit diagram of the following.

(3 marks)

   c.

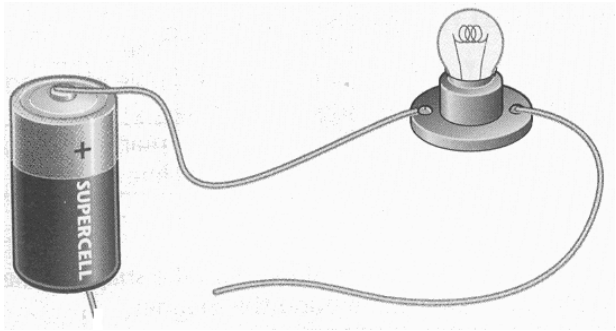

Circuit 2 is incomplete. Paula tries to light up the bulb by completing the circuit using different objects. She uses:

a plastic ruler **an iron nail** **a rubber** **a metal spoon** **an aluminium foil**

Circuit 2

Complete the table by putting each of the above objects in the correct column.

Column A: The bulb lights up with	**Column B**: The bulb does not light up with

Objects in column A are called _____.

Objects in column B are called _____ (5, 2 marks)

www.StudentBounty.com
Homework Help & Pastpapers

StudentBounty.com

5.

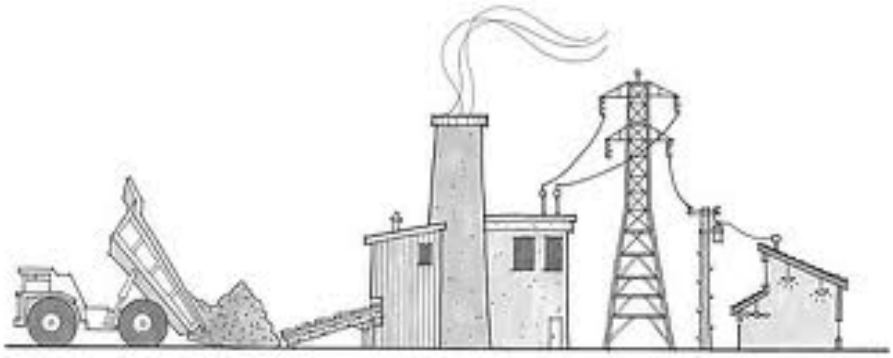

This diagram shows a power station which uses coal to produce electricity.

a. Fill in the blanks by using some of the following words. Each word can be used once, more than once or not at all.

stored movement steam electricity ice fossil heat

Coal and oil are examples of _____fuels. They are formed from the remains of animals and plants that died millions of years ago. When coal or oil are burnt they give up their _____ energy as heat. In the boiler, the heat turns water into _____. This turns the turbine blades like in windmills. When this happens the turbines turn a generator which produces _____. (4 marks)

b. Draw lines to match each energy resource to the correct description.

Energy resource	Description
Solar power	Energy from waves on the sea
Hydroelectric power	Energy from hot rocks underground
Wind power	Energy from sunlight
Wave power	Energy from moving air
Geothermal power	Energy from water moving downhill

(5 marks)

www.StudentBounty.com
Homework Help & Pastpapers

StudentBounty.com

6. Energy can be changed from one form to another. Fill in the blanks to com[illegible]ain energy transfers.

electrical energy 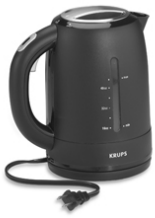 → _____

_____ 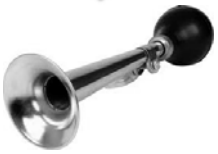 → _____

stored energy 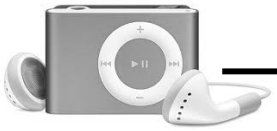 → _____

_____ 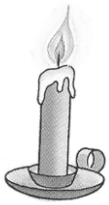 → heat energy + _____

(6 marks)

7.

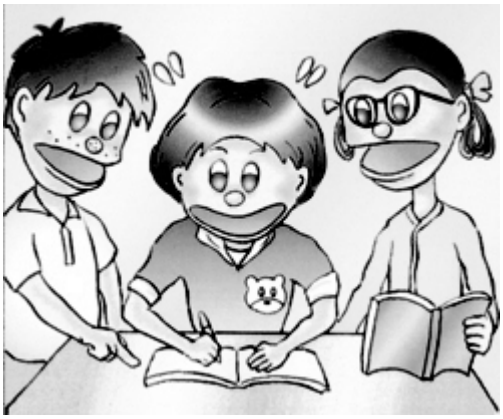

Three students are writing down sentences about **Solids**, **Liquids** and **Gases**.

These are some of their sentences. Say whether each sentence is **TRUE** or **FALSE**.

a. Materials are made of particles. _____

b. Particles in a solid are moving about. _____

c. Particles in a liquid are close together. _____

d. A solid is changed to a liquid by heating. _____

www.StudentBounty.com
Homework Help & Pastpapers

e. A liquid is changed to a gas by cooling. _____

f. The change from a gas to a liquid is called freezing. _____

g. The change from a liquid to a gas is called evaporation _____

h. The change from a solid to a liquid is called melting. _____

(8 marks)

StudentBounty.com

8. There are different methods of separating mixtures. For example:

filtration **evaporation** **distillation** **chromatography** **by a magnet**

Which is the easiest way of separating these mixtures to obtain the material required?

	Mixture	**Material required**	**Separating method**
a.	Sea water	salt	
b.	Soil and water	soil	
c.	Iron and sand	iron	
d.	Sea water	water	
e.	sand and water	sand	
f.	glass and water	water	

(6 marks)

9. This question is about chemicals

a. Fill in the blanks, choosing words from the following list. Each word can be used once, more than once or not at all.

compound **elements** **water** **particles** **mixture** **metal** **nonmetal**

(i) _____ are the smallest parts of matter.

(ii) _____ contain only one type of particle.

(iii) Copper is an example of a _____.

(iv) Oxygen is an example of a _____.

(v) Salt is made up of two different elements joined together. It is an example of a _____.

(5 marks)

www.StudentBounty.com
Homework Help & Pastpapers

StudentBounty.com

b. Write down the name of the elements with these symbols:

O _____ S _____

C _____ N _____

(4 marks)

c. Elements combine to make a wide variety of compounds.

Underline the compounds in this list:

hydrogen, sodium, water, sodium chloride, carbon dioxide

(3 marks)

10. This question is about cells. The following diagram shows two cells. The diagram is not to scale.

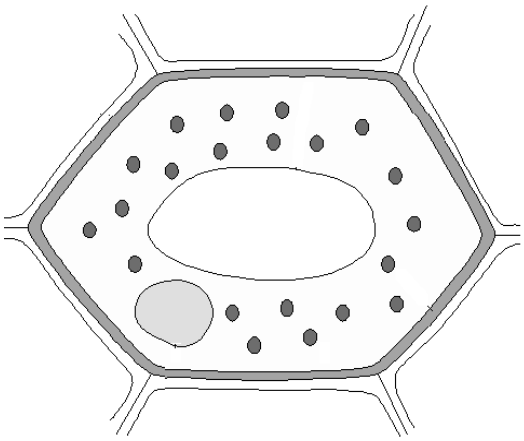

CELL A

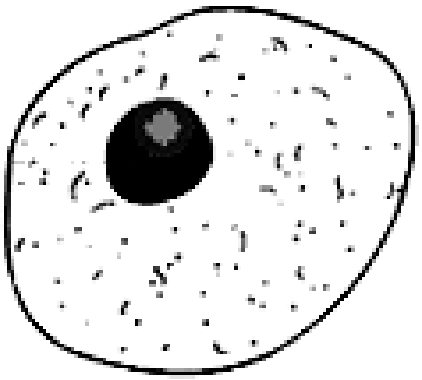

CELL B

a. (i) Which cell is an animal cell? _____

(ii) Which cell is a plant cell? _____

(2 marks)

b. Underline the parts which are usually found in an animal cell.

cell membrane vacuole cell wall cytoplasm nucleus chloroplast

(3 marks)

www.StudentBounty.com
Homework Help & Pastpapers

StudentBounty.com

11. This question is about the male and female reproductive system.

sperm

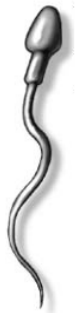

not to scale

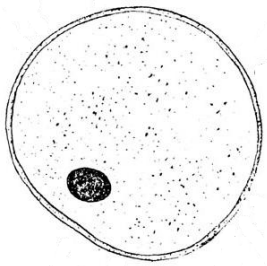

egg

a. What is a sperm? _____

(1 mark)

b. Which part of the female reproductive system produces the egg?

_____ (1 mark)

c. Which part of a sperm cell is used to help it swim? _____

(1 mark)

d.

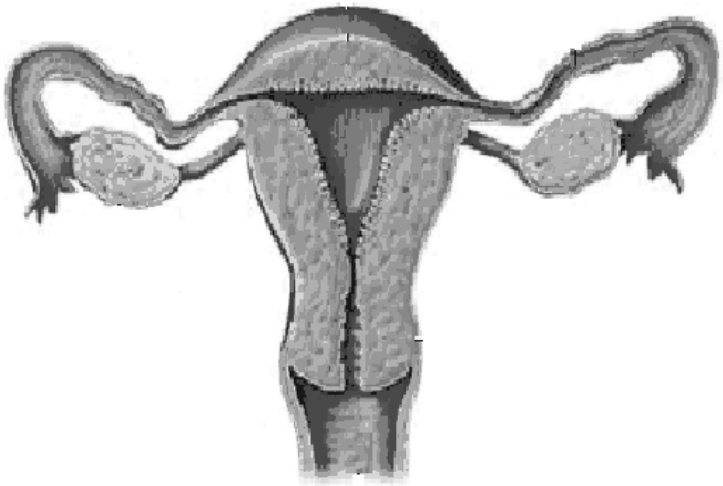

The following diagram shows the female reproductive system. Use the following words to label the diagram.

ovary **uterus** **vagina** **cervix** **oviduct (fallopian tube)**

(5 marks)

e. On the diagram, mark with a letter X, the place where the foetus (young baby) develops?

(1 mark)

www.StudentBounty.com
Homework Help & Pastpapers