Question 1.

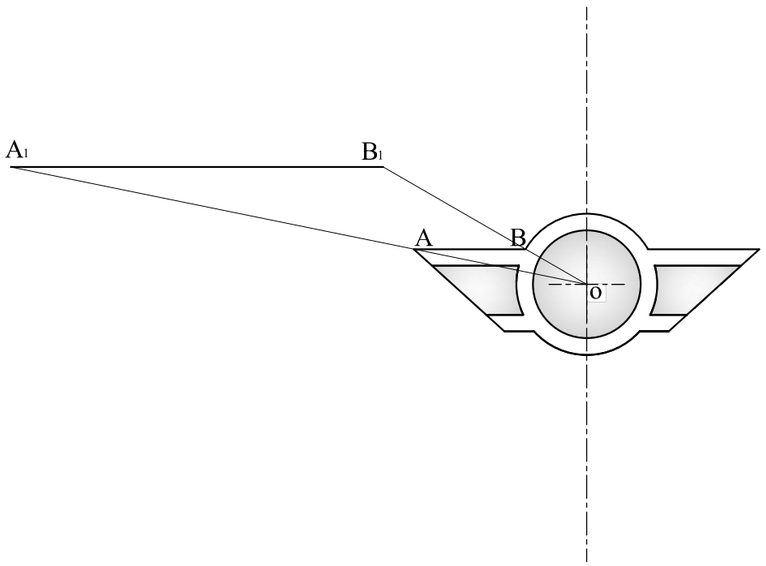

The drawing of a car emblem is shown below. By means of geometrical construction, line AB has been enlarged to A_1B_1.
Complete the construction to enlarge the whole drawing using centre O as the pole.
Note: To save time, construct the left-hand side of the emblem and mirror copy (reflect) the right-hand side.

10 marks

Question 2.

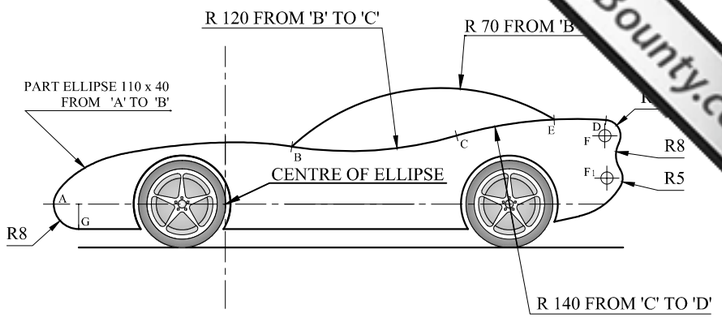

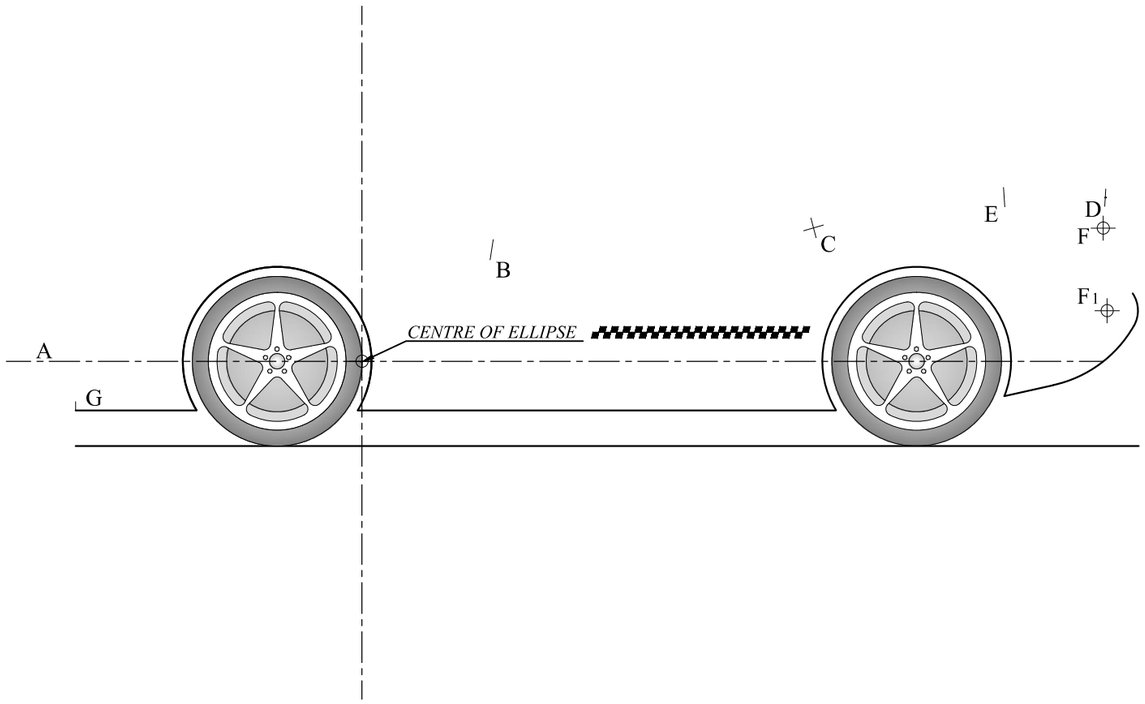

The profile of a sports car is given on the right. Using the given start lines and dimensions, draw the view showing clearly the construction required to complete the part ellipse, and to locate the required centres.
Notes:

- *Start by constructing the part ellipse AB having a major axis of 110mm and a minor axis of 40mm.*
- *Points A, B, C, D, and G are all points of tangencies.*
- *Points B and E are endpoints of arc R70.*
- *F and F_1 are centres of the two R5 arcs.*

16 marks

Sheet 1 of 4

Track 3 _ FORM 4 (2nd Year) _ 2012
GRAPHICAL COMMUNICATI

Class:

StudentBounty.com
www.StudentBounty.com
Homework Help & Pastpapers

Question 5. The figure below shows an incomplete version of a motor vehicle instrument panel. Graphic symbols (two of which are shown enlarged below), indicate the function of the respective instruments / gauges, indicators and warning lights.
The blank indicator lamp situated in the lower centre of the dashboard is intended to remind the driver to **wear the seat belt**. You have been asked to design the required graphic symbol which should have the same characteristics as the symbols given below. In the spaces provided below, draw:

a. one preliminary sketch that illustrates your developing idea,
b. a final developed drawing based on your initial sketch.

12 marks

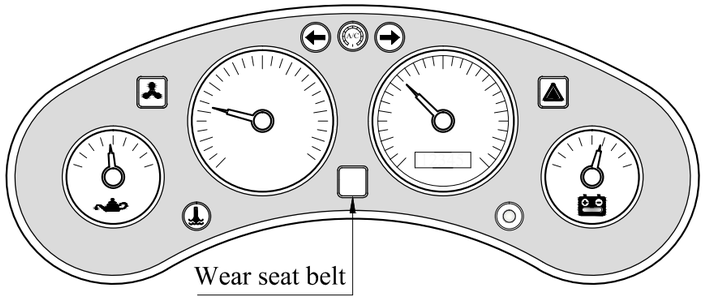

Final Drawing of the Wear Seat Belt symbol

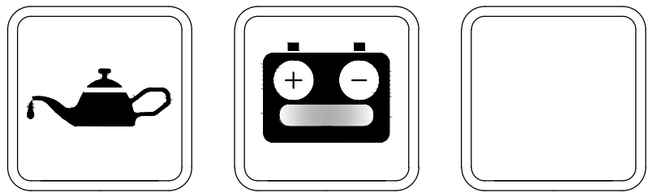

Oil pressure symbol | Battery level symbol | Wear Seat Belt symbol

Preliminary sketch

Question 6.

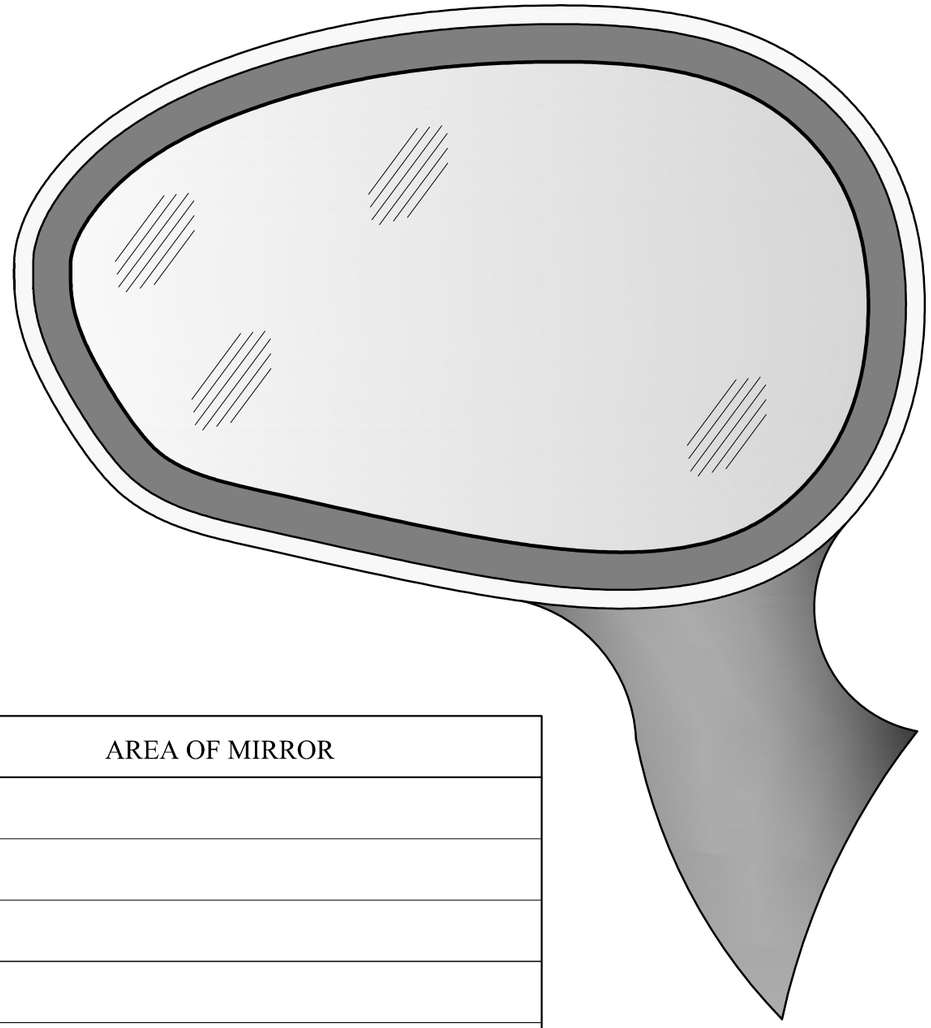

The figure below shows a car side door mirror. Using the space provided bel determine graphically the visible area of the mirror.

12 marks

AREA OF MIRROR
TOTAL AREA OF MIRROR cm ^{2}

Sheet 3 of 4

Track 3 _ FORM 4 (2nd Year) _ 2012
GRAPHICAL COMMUNICATI

Class:

StudentBounty.com
www.StudentBounty.com
Homework Help & Pastpapers

Question 7.

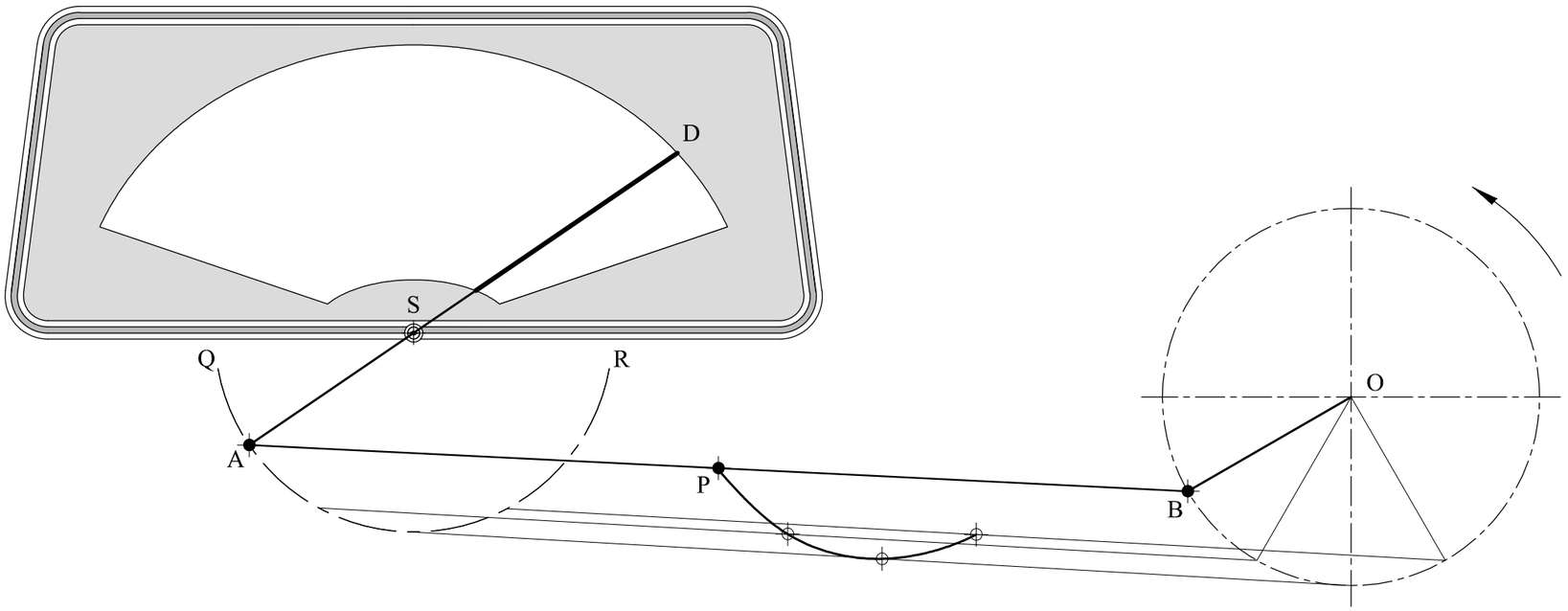

The drawing shows a car windscreen wiper mechanism which consists of the following items:

- fixed pivots O and S
- crank OB
- link AB
- wiper AD

Crank OB rotates about fixed pivot O.
Link AB is pivoted at A and B.
Wiper AD oscillates about fixed pivot S.
Pivot A oscillates about pivot S along the path of arc QR.
The locus of point P for the first quarter turn of the crank is given.

Plot the locus traced out by the mid-point P of link AB for the remaining three quarters of a revolution of crank OB.

12 marks

Question 8.

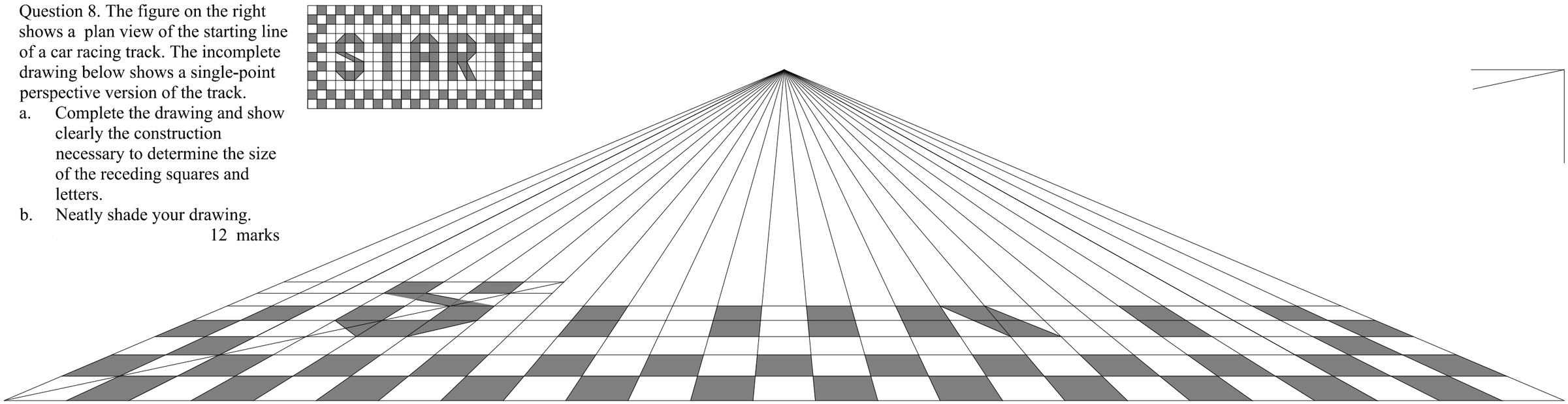

The figure on the right shows a plan view of the starting line of a car racing track. The incomplete drawing below shows a single-point perspective version of the track.

a. Complete the drawing and show clearly the construction necessary to determine the size of the receding squares and letters.
b. Neatly shade your drawing.

12 marks

Sheet 4 of 4

Track 3 _ FORM 4 (2nd Year) _ 2012
GRAPHICAL COMMUNICATI

Class:

StudentBounty.com
www.StudentBounty.com
Homework Help & Pastpapers

Question 3. A pictorial view, an end view, a plan view and an incomplete front view of a LINKAGE BRACKET are given.

a. Complete the sectional front A-A.

b. Print the angle of the projection used.

10 marks

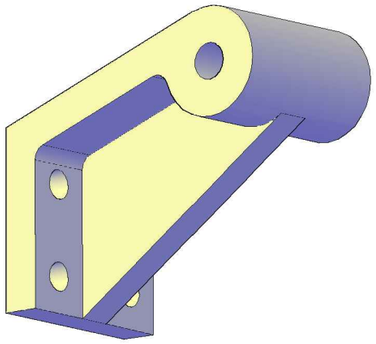

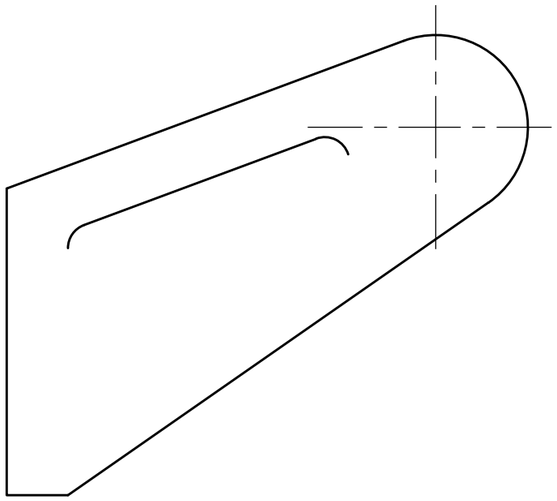

SECTIONAL FRONT ELEVATION A-A

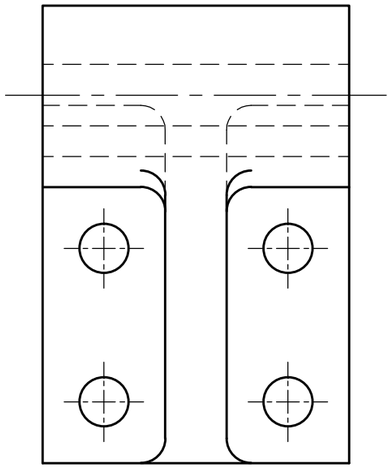

END ELEVATION

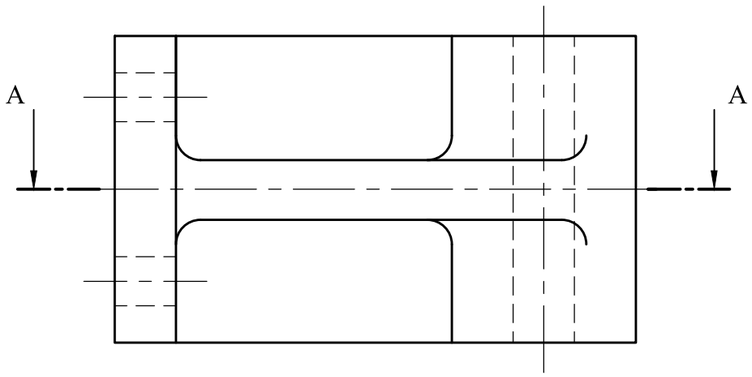

PLAN (AS SEEN FROM BELOW)

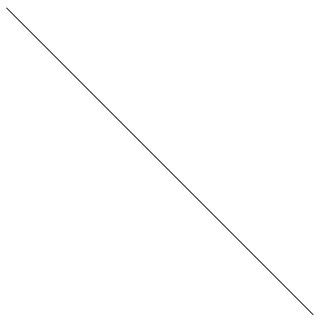

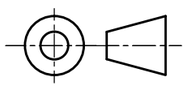

.....ANGLE PROJECTION

Question 4.

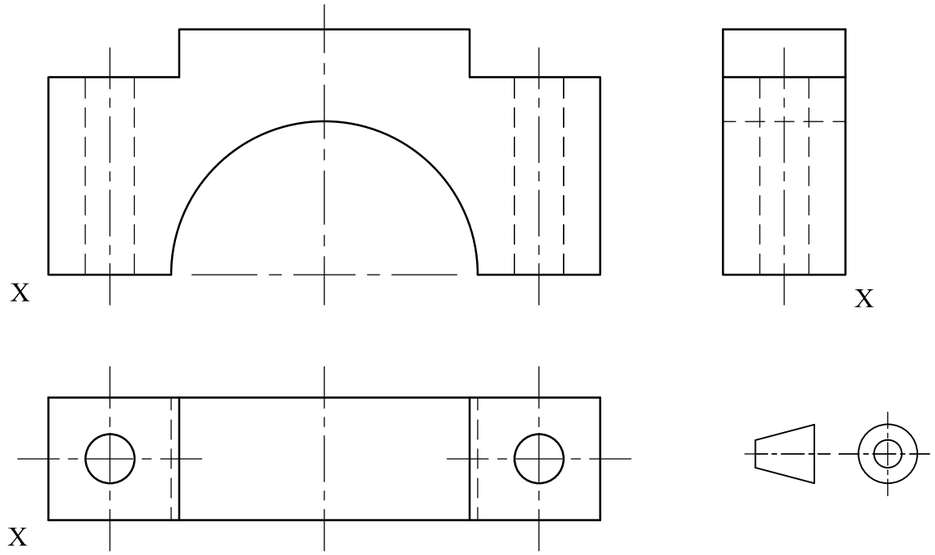

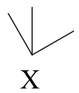

Three **full size** orthographic views of a car engine BEARING CAP are give
Measure the given drawings and:

a. insert three important linear dimensions,

b. insert two important radial dimensions,

c. using the given start lines below, project a planometric view of the Bearing Cap.

Note: Place corner X at the lowermost position. 16 marks

Sheet 2 of 4

Track 3 _ FORM 4 (2nd Year) _ 2012
GRAPHICAL COMMUNICATI

Class:

StudentBounty.com
www.StudentBounty.com
Homework Help & Pastpapers