SECONDARY SCHOOL ANNUAL EXAMINATIONS 2002

Educational Assessment Unit – Education Division

FORM 1 **INFORMATION TECHNOLOGY** **TIME: 1 hr 30 min**

Name: _____ Class: _____

Answer ALL the questions.

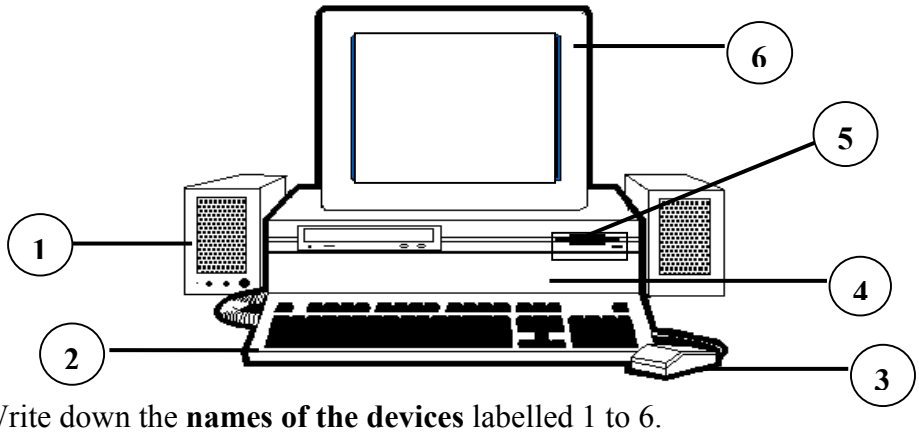

1 (a) The diagram below shows a typical **computer system**.

i) Write down the **names of the devices** labelled 1 to 6.
One has been done for you.

1 _____ 1

2 Keyboard

3 _____ 1

4 _____ 1

5 _____ 1

6 1

ii) Name another common **Output device** that is <u>not shown</u> in the diagram above.

_____ 1

(b)

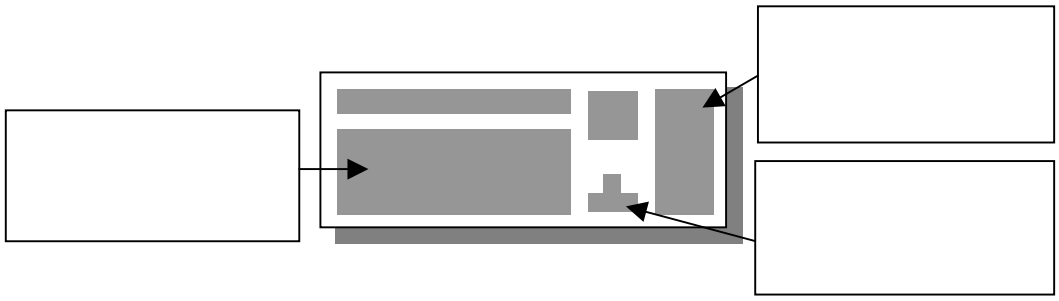

i) A simple diagram of the **keyboard** is shown below. Write the following words in the boxes to label the keys.

Numeric keypad **Qwerty keys** **Arrow keys**

3

ii) Write down the name of the **key** that is used to type words in **capital letters**. _____ 1

2 Katie switched on the computer and the picture shown below appeared on the screen.

(a)

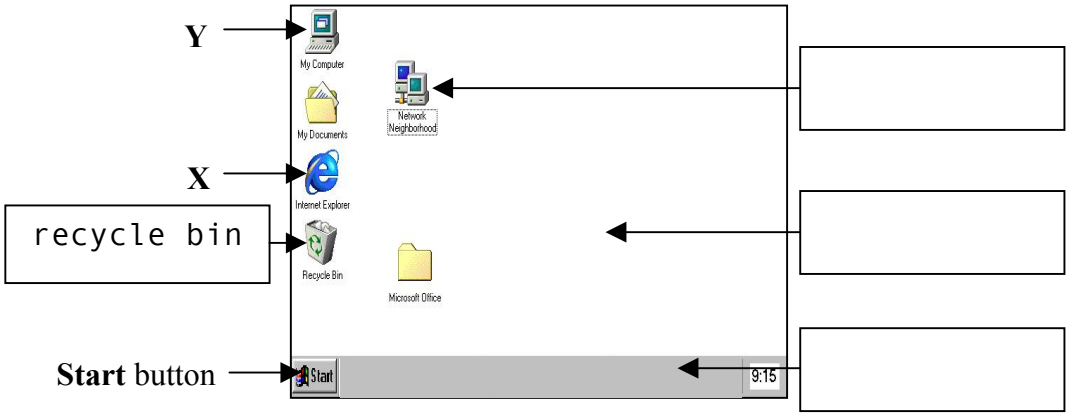

i) Use three of the following words to **label the picture**. *One has been done for you.*

desktop **window** **icon** **taskbar** **recycle bin**

3

ii) Katie clicked the **Start** button and the pop-up menu appeared. Write down two things that **she can do** with the commands in the menu.

1 _____ 1

2 _____ 1

iii) What is the **item labelled X** in the picture above, **used for**?

_____

_____ 2

(b)

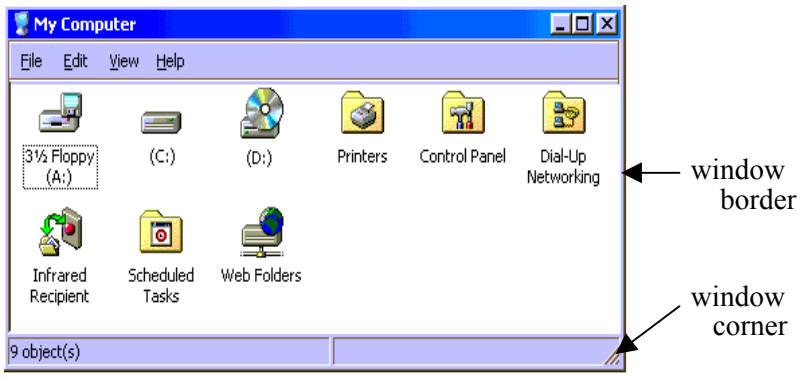

She double clicked on the **item labelled Y** in the picture above and the **Window** shown below appeared on the screen.

i) Write down the **names of the four menus** that are found in the Menu bar.

2

ii) Letter **(A:)** refers to the **Floppy Disk**. Which letter represents the **hard disk**?

_____ 1

iii) What is the window **border** or the window **corner used for**?

_____

_____ 2

iv) Look carefully at the Window on the previous page and then **draw the buttons** (in the squares below) that she must click to do the following:

- Maximise the window. 1
- Minimise the window. 1
- Close the window. 1

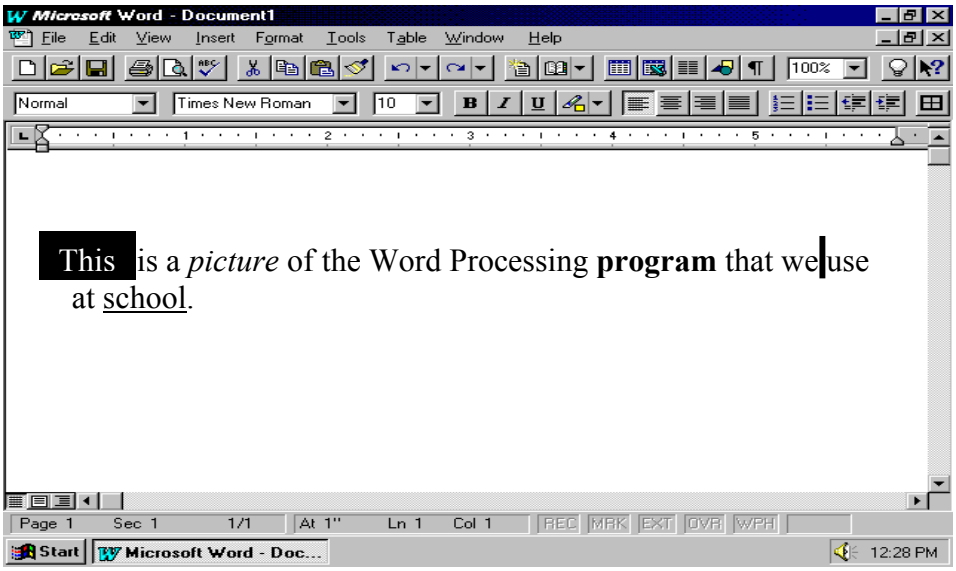

3 (a) James is using the **Word Processing program** on the computer. A picture of his screen is shown below.

i) Fill in the blanks in the paragraph below using the following words:

cursor backspace highlighted italics bold delete school

The word '_____' is underlined and the word 'picture' 1

is in _____ . The word 'program' is typed in 1

_____. You can also see the _____ 2

between the words 'we' and 'use'. If James clicks the

_____ key on his keyboard, the letter 'e' will be 1

deleted. While if he clicks the _____ key the letter 'u' 1

will be deleted. The word 'This' is _____! 1

ii) James used the **Cut, Copy** and **Paste** buttons. Write down the **names of the two buttons** that he used to:

	Button 1	*Button 2*	
• Put a similar sentence elsewhere on the page.			1
• Move a sentence to a new position.			1

(b)

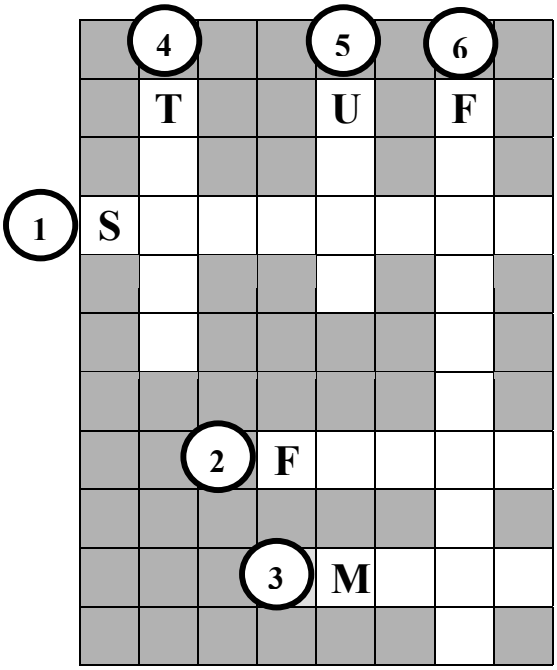

Refer to the picture of the Word Processing program on the previous page to **complete the crossword puzzle** below:

Across:

1 The Cut, Copy and Paste buttons are found in this Toolbar. 1

2 '*Times New Roman'* and '*Arial*' are examples of these. 1

3 The *File*, *Edit, View, Insert, etc.* are found in this bar. 1

Down:

4 This bar is used to drag the window to a new position on the screen. 1

5 When this button is clicked the last action is removed. 1

6 The *Bold, Italic* and *Underline* buttons are found in this Toolbar. 1

4 (a) Maria has a manual **typewriter** and a **computer with the Word Processing program**, at home. Give two reasons why Maria finds its better to use the computer rather than the typewriter, to prepare her English composition.

1 _____

_____ 2

2 _____

_____ 2

(b)

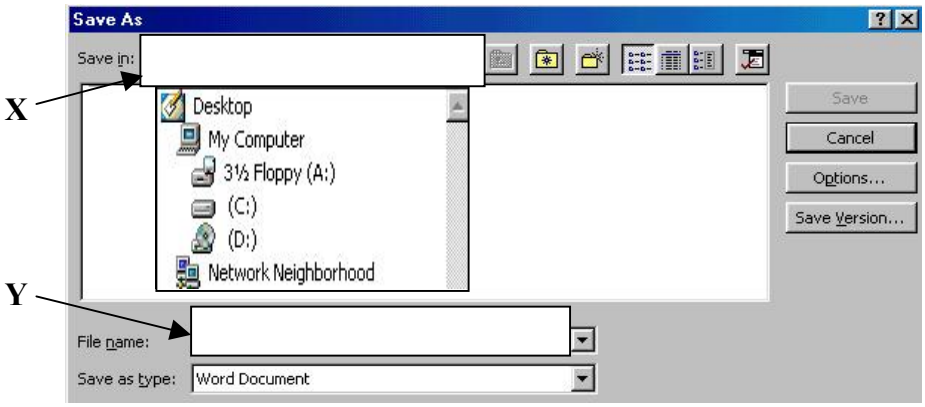

She wanted to store her work on the **floppy disk** and name it '**Composition**'.

i) Fill the boxes marked **X** and **Y** in the picture below with the appropriate words.

1

1

ii) Write down the **name of the button** from the picture above that she must click to store her work on the floppy disk. _____ 1

(c) Give one reason why Maria needs to **store her work on the floppy disk** rather than on the hard disk only. 2

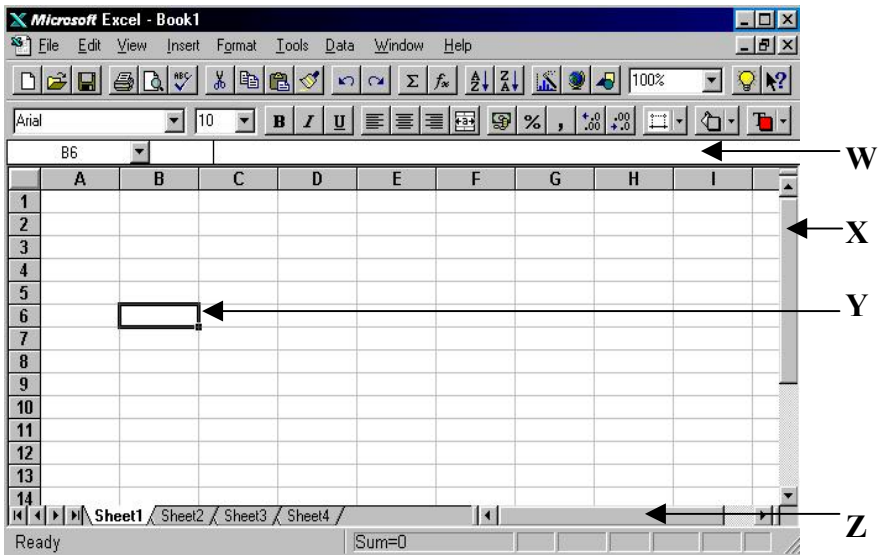

5 Helen is using the Spreadsheet Program. A picture of **the spreadsheet program** is shown below.

(a) Complete the sentences below using the following words:

columns **active** **references** **formula**
horizontal **Arial** **rows** **vertical** **10**

i) A spreadsheet consists of _____ and _____. 2

ii) Letter **W** is pointing to the _____ bar. 1

iii) Letter **X** is the _____ scrollbar. 1

iv) Letter **Y** shows the _____ cell. 1

v) Letter **Z** is pointing to the _____ scrollbar. 1

vi) The selected font type is _____ and the font size is _____. 2

vii) A8 and H3 are examples of cell _____ . 1

(b) Helen may type one of **three (3) different items** in a spreadsheet cell. Write them down in the boxes below.

	Items	
1		1
2		1
3		1

(c) Write whether the following statements are **True** (**T**) or **False** (**F**).

i)	The spreadsheet program is used for calculations.		1
ii)	The '+' sign is used in the spreadsheet for subtraction.		1
iii)	Letters of the alphabet are used to refer to the rows.		1
iv)	A formula must begin with the symbol '&'.		1
v)	A spreadsheet cannot be printed.		1
vi)	Columns may have different widths.		1

6 Anthony is using the **spreadsheet program** instead of a calculator to do some arithmetic additions. He **typed the numbers** shown below.

	A	B	C
1			
2	**56**		
3	**120**		
4			
5	**7**		
6	**22**		
7			

(a) Complete the following tasks by **writing the formulas** in the spreadsheet cells of the diagram above.

	Write in cell	*Arithmetic operation to do*	
i)	B3	The sum (total) of the numbers in A2 and A3.	1
ii)	B6	The sum (total) of the numbers in A5 and A6.	1
iii)	B7	The sum (total) of the four numbers given in the diagram.	2

(b) In cell A7 Anthony typed the formula **=22 + 3** to add 3 to the contents of cell A6 and got the correct answer of **25**.

i) What will be the answer if he **changes** the contents of **A6 from 22 to 20**? 1

ii) Explain why his **formula is wrong**? 2

iii) In the box on the right, write down the **formula he should have typed** in cell A7. 2

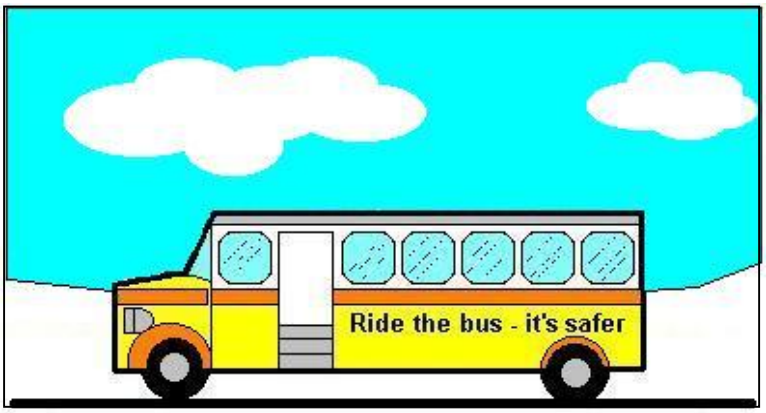

7 Jane produced the following **drawing of a Maltese bus** on the school computer.

(a) Write down the name of the **program** that she used to produce the drawing. 1

(b) i) What key from the keyboard did she press, together with the **Ellipse** tool, to draw **perfect circles** for the wheels? 1

ii) The bus has six windows but she drew only one. Write down the **names of the two commands** that Jane used to produce the other windows? 2

(c)

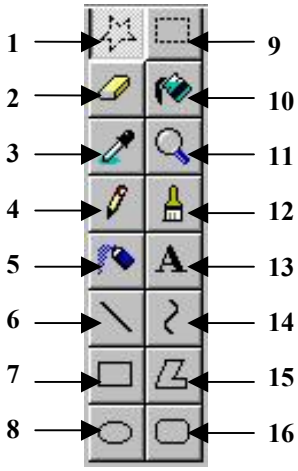

The picture on the right shows the **toolbox** she used to produce the drawing.

Write the **tool number** for each of the following questions.

- Which tool did she use to draw the **thick outline of the bus**? 1
- Which tool did she use to draw the **door**? 1
- Which tool did Jane use to draw the **windows with rounded corners**? 1
- Which tool did she use to draw the **cloud shapes**? 1
- Which tool did she use to **fill the sky with colour**? 1

(d) She copied the bus for three times and produced the picture shown below.

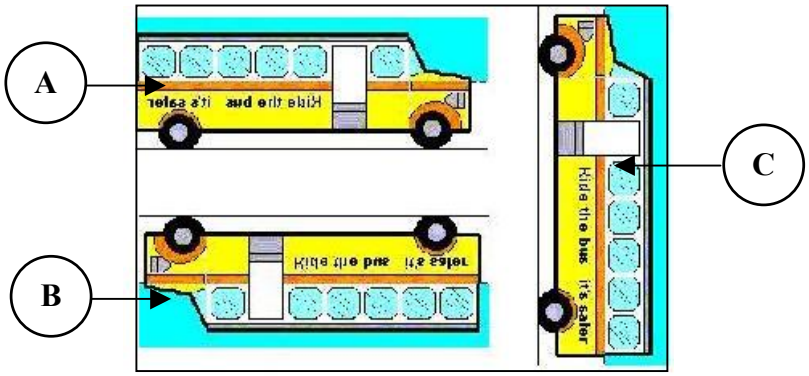

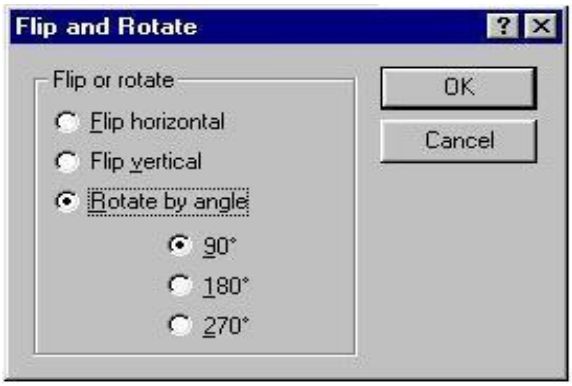

Use the **names of the commands** shown on the right, to complete the sentences below.

Refer to the three buses A, B and C shown on the previous page.

i) Bus **A** was produced by selecting _____ . 1

ii) Bus **B** was produced by selecting _____ . 1

iii) Bus **C** on the previous page was produced by clicking the

_____ and _____ . 2

---

8 This question is on the **Internet**.

(a) Tick (□) whether the following statements are **True** or **False**.

		True	False	
i)	The Internet is a **large electronic store** of information.			1
ii)	The Internet is a **Local Area Network** (LAN).			1
iii)	The Internet is also called **World Wide Web** (WWW).			1
iv)	A **website** may have **only text** (words).			1

(b) Read the passage below and fill in the blanks using the following words:

password **service** **modem** **username**
browser **provider** **internet**

In order to connect to the internet from home, most people use a _____ which is a device connected between the computer 1

and the telephone line. Besides this device, you also need an _____ _____ _____. 3

An ISP is a company that give you access to the Internet. It gives you a _____ and a _____ which 2

you have to type in order to log on to their system.

You also need to have Internet software installed on your computer, this software is called the Internet _____. 1