Key stage 1

Level 3

Mathematics booklet

2003

Name

Score

Level

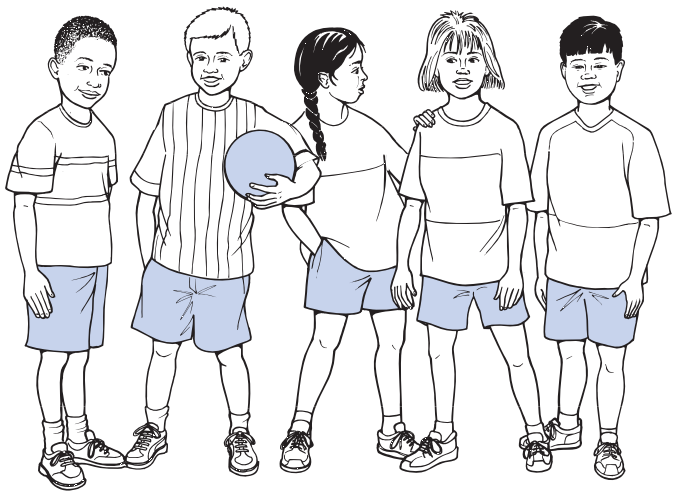

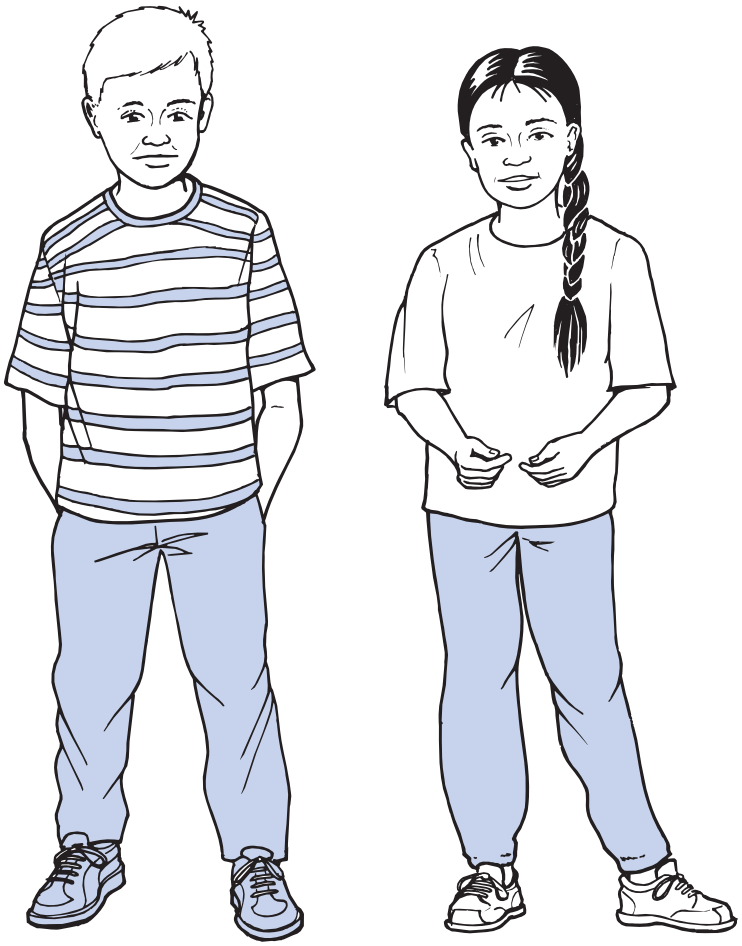

Harry Sita

Practice question

a

b

2

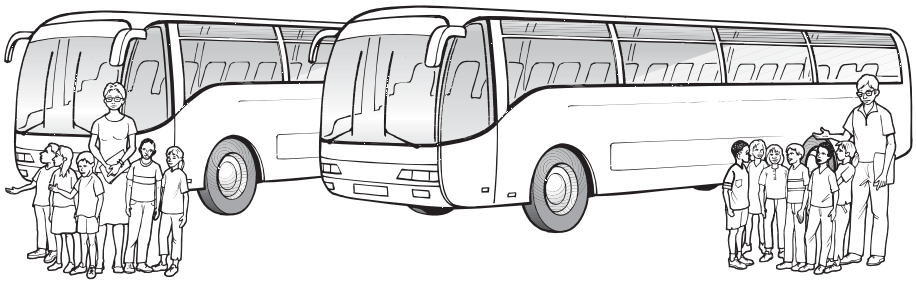

c

3

faces

d

4

e

5

grams

f

Practice question

Here are some signs.

$=$ $+$ $-$

Write a sign in each box to make this correct.

90 ☐ 70 ☐ 20

6 Here are some signs.

$\times$ $=$ $\div$

Write a sign in each box to make this correct.

20 ☐ 4 ☐ 5

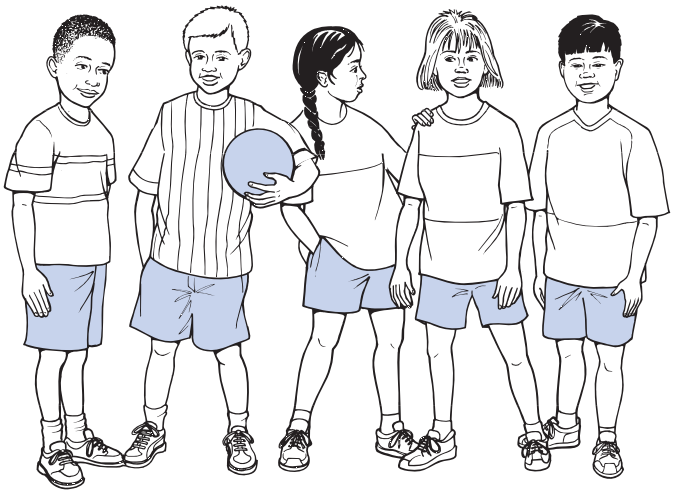

7 There are **35** children.

They get into teams of **5**

How many teams are there altogether? teams

8 Write the missing number.

256 to the nearest **100** →

9 Write the total.

$$138 + 62 =$$

10 Look at these amounts.

£70.07 £70.70

£7.70 £7.07

Write the amounts in order in the boxes.

£	£	£	£

least **most**

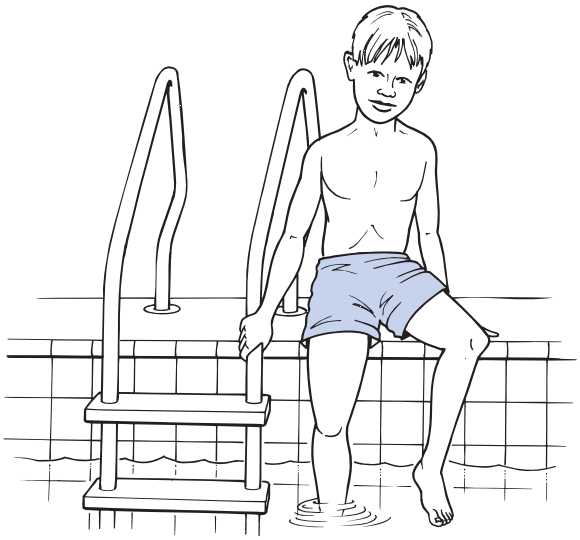

11 The table shows the times when some children start their swimming lessons.

name	time
Desi	9. 15 am
Ella	9.45 am
Harry	8.45 am
Sita	7. 15 am
Tom	8. 15 am
Vicky	7.45 am

Which **2** children have lessons between Harry and Sita?

and

12 Look at these digit cards.

8	9	7

a Use each card **once** to make the **largest** number.

b Use each card **once** to make the smallest **even** number.

13 **One** shape is in the wrong place on this sorting diagram.

Draw a cross (×) on it.

	is a triangle	is **not** a triangle
has a right angle	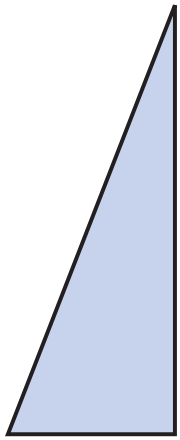	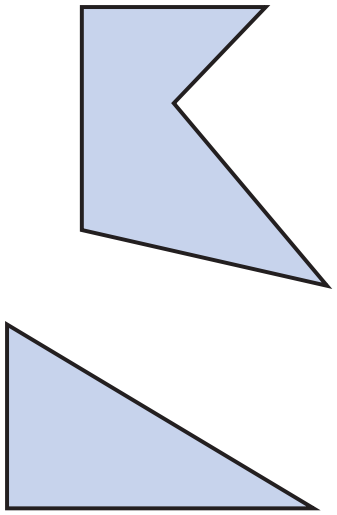
does **not** have a right angle	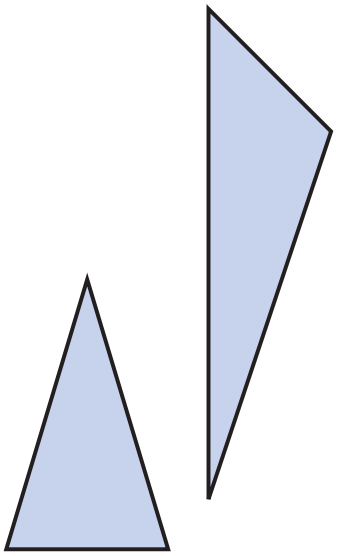	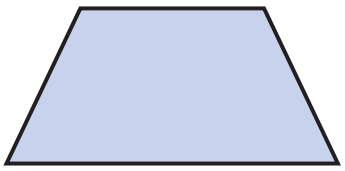

14 Harry leaves school at 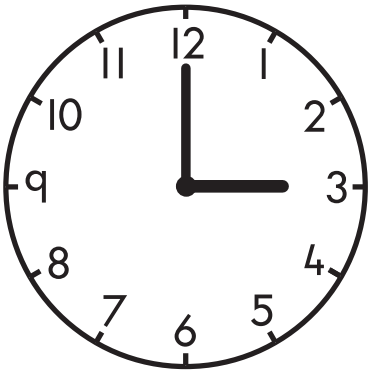

He gets home at 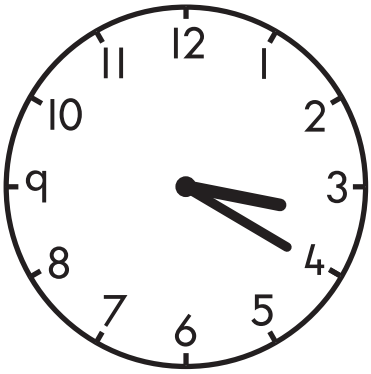

How long does he take to get home? minutes

15 Match each addition to its answer.

One is done for you.

20 + 20 + 20	320
	30
	60
80 + 80 + 80 + 80	300
	360
60 + 60 + 60 + 60 + 60	340

16 Write the answer.

$$176 - 49 =$$

17

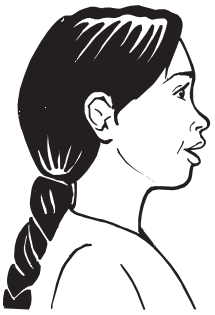

Sita

On my 3rd birthday,
I was **95cm** tall.
Now I am **28cm taller**.

How tall is Sita now? _____ cm

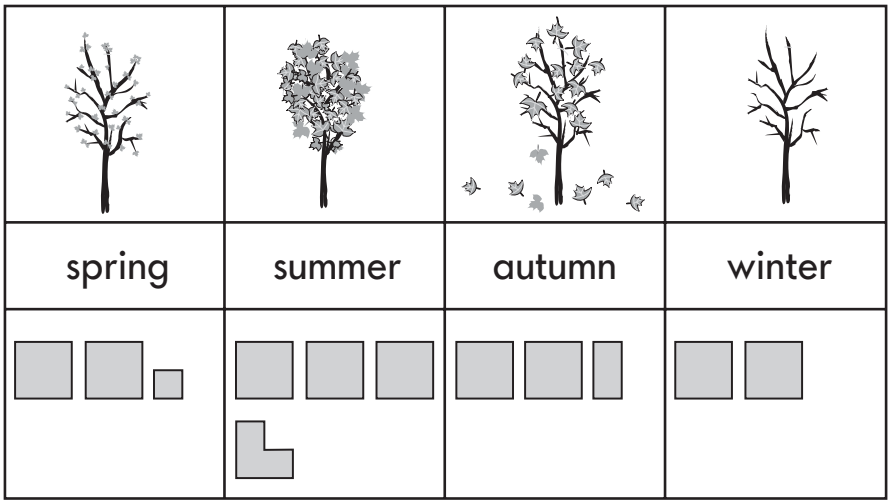

18 Some children made a pictogram.

Seasons our birthdays are in

stands for → 4 children

a There is an **even** number of birthdays in **2** seasons.

Which seasons are they?

_____ **and** _____

b How many children have a birthday in the **summer**?

_____ children

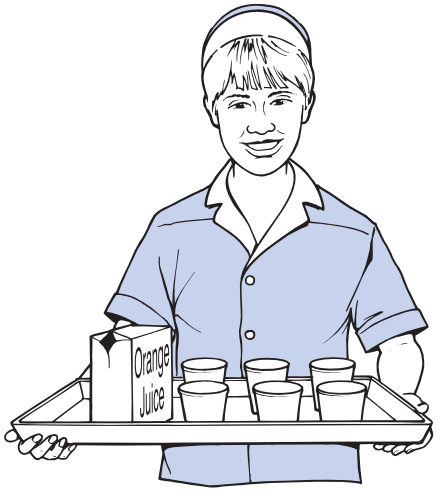

19 A carton of orange fills **6** cups.

Mrs Green wants to fill **50** cups with orange.

How many cartons of orange does she need to buy?

Show how you work it out in the box.

cartons

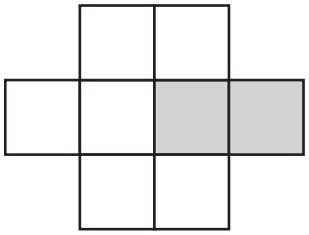

20 Some squares have been shaded.

Shade more squares so that $\frac{3}{4}$ of the shape is shaded.

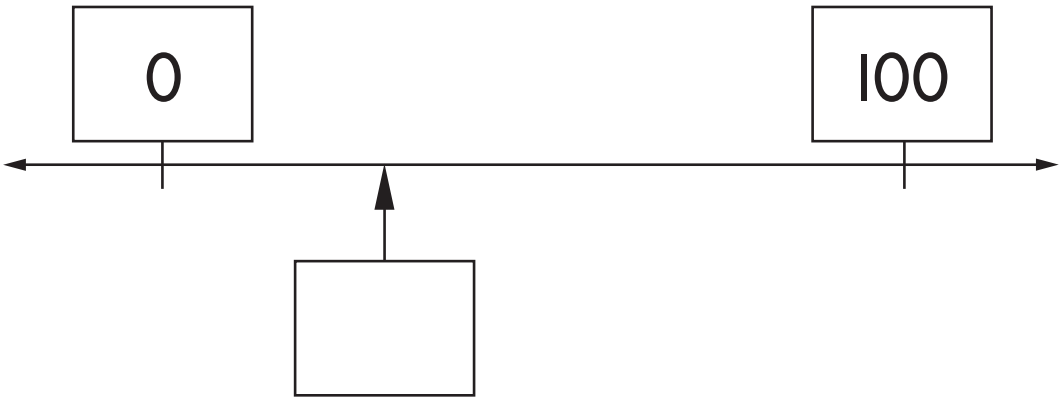

21 Estimate the number marked by the arrow.

Write the number in the empty box.

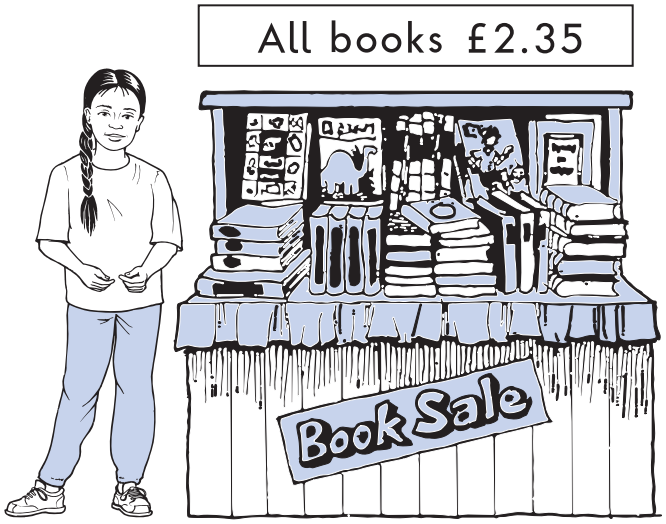

22 Sita had **£10**

She spent **£2.35**

How much money did she have left?

£

23 Sita had a square.

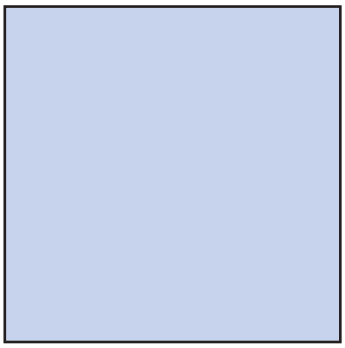

She cut a triangle of this size off **each** corner.

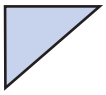

What is the name of the shape that is left?

Tick (✓) it.

square

pentagon

hexagon

heptagon

octagon

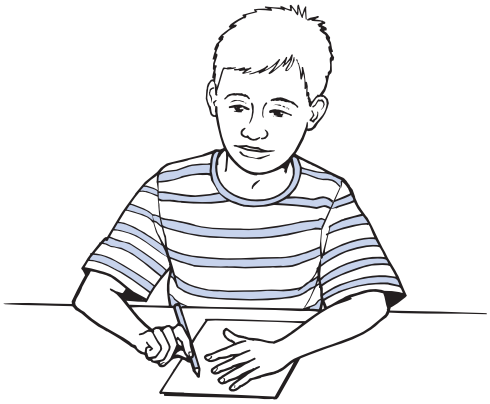

24 Harry worked out the correct answer to **70 ÷ 5**

His answer was **14**

Show how he could have worked out his answer.

14

25 Write the missing number in the box.

$$456 + \square = 710$$

26 Write a number in each box to make this correct.

$$300 \div 2 = \square \times \square$$

© Qualifications and Curriculum Authority 2003

255733