StudentBounty.com

UNSW Global
THE UNIVERSITY OF NEW SOUTH WALES
SYDNEY • AUSTRALIA

PAPER B

Practice Questions

ICAS International Competitions and Assessments for Schools

DO NOT OPEN THIS BOOKLET UNTIL INSTRUCTED.

STUDENT'S NAME:

Read the instructions on the **ANSWER SHEET** and fill in your **NAME, SCHOOL** and **OTHER INFORMATION**.
Use a 2B or B pencil.
Do **NOT** use a pen.
Rub out any mistakes completely.

You **MUST** record your answers on the **ANSWER SHEET**.

MATHEMATICS

Mark only **ONE** answer for each question.
Your score will be the number of correct answers.
Marks are **NOT** deducted for incorrect answers.

Use the information provided to choose the **BEST** answer from the four possible options.
On your **ANSWER SHEET** fill in the oval that matches your answer.

You may use a ruler and spare paper.
You are **NOT** allowed to use a calculator.

Educational Assessment Australia

www.StudentBounty.com
Homework Help & Pastpapers

StudentBounty.com

1.

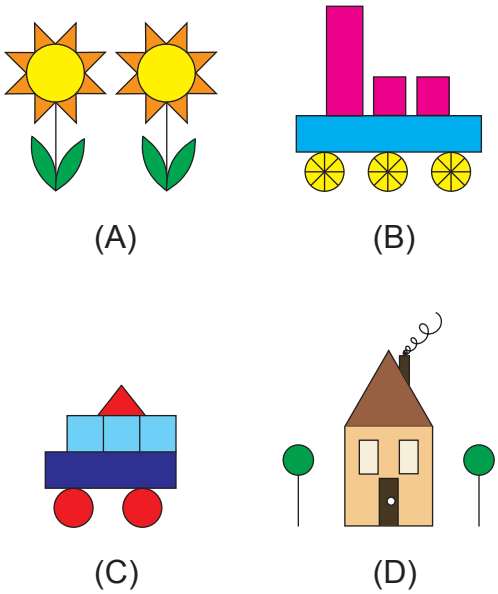

Which picture has 3 squares and 2 circles in it?

2. Which line is the longest?

(A) _____

(B) _____

(C) _____

(D) _____

3.

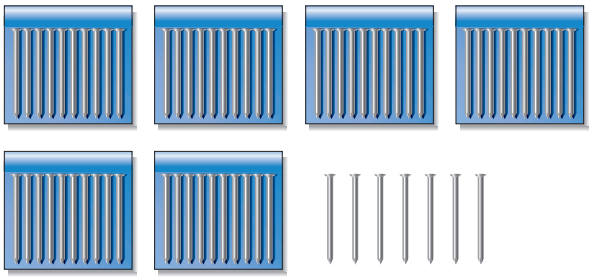

Steve has nails in packs of ten and some left over, as shown.

How many nails does Steve have altogether?

(A) 13
(B) 67
(C) 76
(D) 607

4.

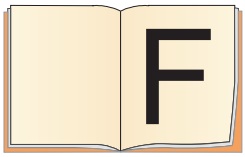

Kumar wrote the letter 'F' on a piece of paper.

When he turned the page, the 'F' showed through on the other side.

What did the 'F' look like on the other side of the page?

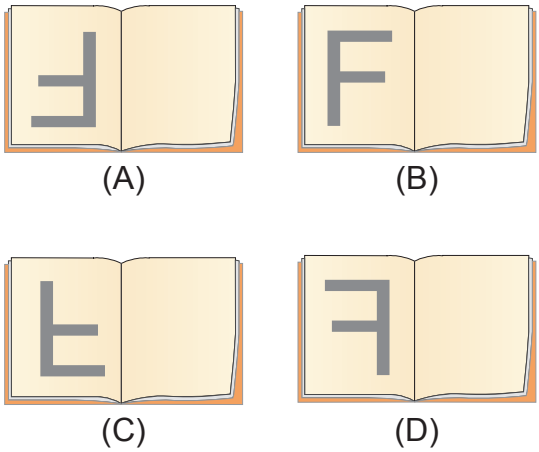

5.

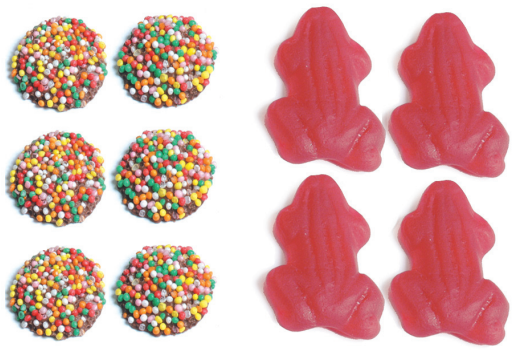

Six chocolate buttons cost the same as four red frogs.

How many chocolate buttons cost the same as ten red frogs?

(A) 12
(B) 15
(C) 18
(D) 20

www.StudentBounty.com
Homework Help & Pastpapers

This page may be used for working.

StudentBounty.com

www.StudentBounty.com
Homework Help & Pastpapers

StudentBounty.com

Acknowledgment

Copyright in this booklet is owned by Educational Assessment Australia, UNSW Global Pty Limited, unless otherwise indicated. Every effort has been made to trace and acknowledge copyright. Educational Assessment Australia apologises for any accidental infringement and welcomes information to redress the situation.

The following year levels should sit THIS Paper:

Australia	Year 4
Brunei	Primary 4
Hong Kong	Primary 4
Indonesia	Year 5
Malaysia	Standard 4
New Zealand	Year 5
Pacific	Year 4
Singapore	Primary 3
South Africa	Grade 4

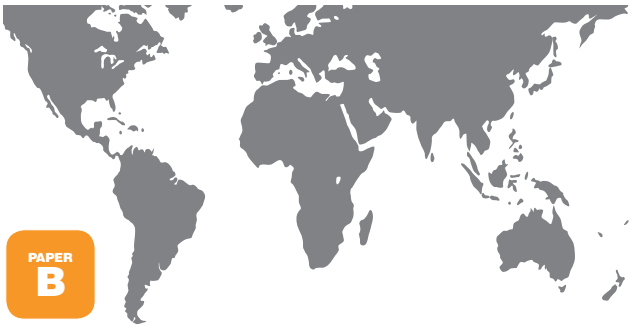

PAPER **B**

UNSW Global
THE UNIVERSITY OF NEW SOUTH WALES
SYDNEY • AUSTRALIA

Educational Assessment Australia
eaa.unsw.edu.au

© 2012 Educational Assessment Australia. EAA is an education group of UNSW Global Pty Limited, a not-for-profit provider of education, training and consulting services and a wholly owned enterprise of the University of New South Wales. ABN 62 086 418 582

www.StudentBounty.com
Homework Help & Pastpapers

PAPER **B** | **M**

ICAS International Competitions and Assessments for Schools

UNSW THE UNIVERSITY OF SYDNEY

StudentBounty.com

HOW TO FILL OUT THIS SHEET:

USE 2B OR B PENCIL

- Rub out all mistakes completely.
- Print your details clearly in the boxes provided.
- Make sure you fill in only one oval in each column.

EXAMPLE 1: Debbie Bach

FIRST NAME: DEBBIE — LAST NAME: BACH

EXAMPLE 2: Chan Ai Beng

FIRST NAME: CHAN — LAST NAME: AI BENG

EXAMPLE 3: Jamal bin Abas

FIRST NAME: JAMAL BIN — LAST NAME: ABAS

FIRST NAME to appear on certificate

LAST NAME to appear on certificate

PRACTICE QUESTIONS

Are you male or female?

○ Male ○ Female

Does anyone in your home usually speak a language other than English?

○ Yes ○ No

School name: _____

DATE OF BIRTH

Day	Month	Year
0 0	0 0	0 0
1 1	1 1	1 1
2 2	2	2 2
3 3	3	3 3
4	4	4 4
5	5	5 5
6	6	6 6

CLASS (optional)

A K
B L
C M
D N
E O
F P
G Q

www.StudentBounty.com
Homework Help & Pastpapers

StudentBounty.com

TO ANSWER THE QUESTIONS

Example: 4 + 6 =

(A) 2
(B) 9
(C) 10
(D) 24

The answer is 10, so fill in the oval Ⓒ, as shown.

Ⓐ Ⓑ ● Ⓓ

USE 2B OR B PENCIL

START

1	Ⓐ	Ⓑ	Ⓒ	Ⓓ
2	Ⓐ	Ⓑ	Ⓒ	Ⓓ
3	Ⓐ	Ⓑ	Ⓒ	Ⓓ
4	Ⓐ	Ⓑ	Ⓒ	Ⓓ
5	Ⓐ	Ⓑ	Ⓒ	Ⓓ

PAPER

International

www.StudentBounty.com
Homework Help & Pastpapers

QUESTION	KEY	SOLUTION	STRAND	LEVEL OF DIFFICULTY
1	C	The picture in (C) has 3 squares and 2 cirlces.	Space and Geometry	Easy
2	B	Measure the lines. Line B is the longest.	Measurement	Easy
3	B	There are six packs of ten nails (that is 60 nails) and seven nails left over; together they make 67.	Number and Arithmetic	Easy
4	D	The image is a reflection of the letter 'F' on the spine of the book.	Space and Geometry	Easy
5	B	Six chocolate buttons cost the same as four red frogs. This means that three chocolate buttons cost the same as two red frogs. Therefore, count by threes to calculate that 6 chocolate buttons cost as much as 4 red frogs, 9 chocolate buttons cost as much as 6 red frogs, 12 chocolate buttons cost as much as 8 red frogs and 15 chocolate buttons cost as much as 10 red frogs. Therefore, the correct answer is 15.	Number and Arithmetic	Hard

Level of difficulty refers to the expected level of difficulty for the question.

Easy	more than 70% of candidates will choose the correct option
Medium	about 50–70% of candidates will choose the correct option
Medium/Hard	about 30–50% of candidates will choose the correct option
Hard	less than 30% of candidates will choose the correct option

StudentBounty.com
www.StudentBounty.com
Homework Help & Pastpapers

StudentBounty.com

www.StudentBounty.com
Homework Help & Pastpapers