StudentBounty.com

UNSW Global
THE UNIVERSITY OF NEW SOUTH WALES
SYDNEY • AUSTRALIA

PAPER B

Practice Questions

ICAS International Competitions and Assessments for Schools

DO NOT OPEN THIS BOOKLET UNTIL INSTRUCTED.

STUDENT'S NAME:

Read the instructions on the **ANSWER SHEET** and fill in your **NAME, SCHOOL** and **OTHER INFORMATION**.
Use a 2B or B pencil.
Do **NOT** use a pen.
Rub out any mistakes completely.

You **MUST** record your answers on the **ANSWER SHEET**.

COMPUTER SKILLS

Mark only **ONE** answer for each question.
Your score will be the number of correct answers.
Marks are **NOT** deducted for incorrect answers.

Use the information provided to choose the **BEST** answer from the four possible options.
On your **ANSWER SHEET** fill in the oval that matches your answer.

Educational Assessment Australia

www.StudentBounty.com
Homework Help & Pastpapers

StudentBounty.com

1.

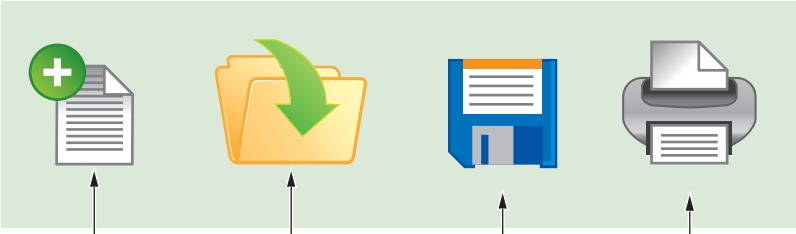

Krish wants to print a document. Which icon should he click?

(A) (B) (C) (D)

2. Which of the following is an example of software?

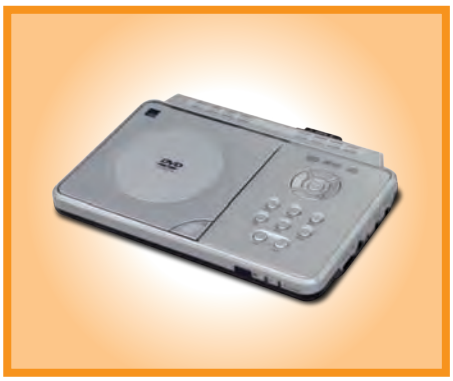

(A) a DVD player

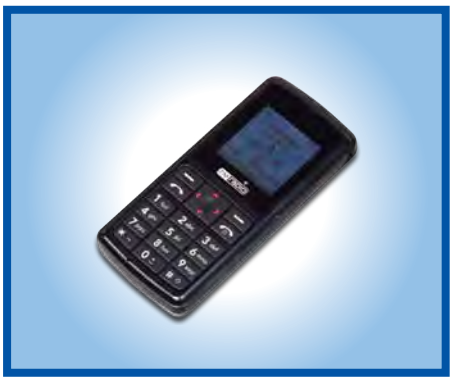

(B) a mobile phone

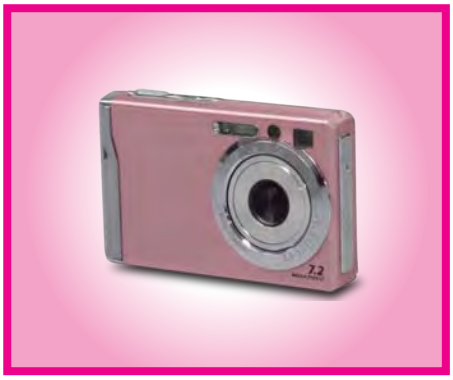

(C) a digital camera

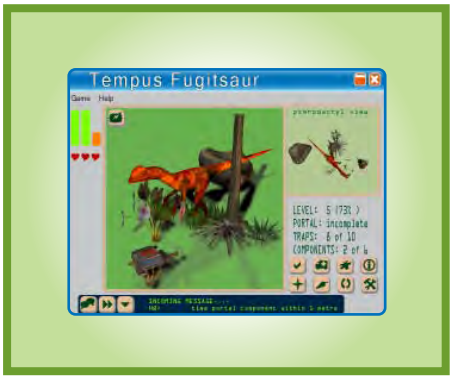

(D) a computer game

www.StudentBounty.com
Homework Help & Pastpapers

StudentBounty.com

Use the following information to answer questions 3 and 4.

Adam wrote an email to his friend Helen.

3.

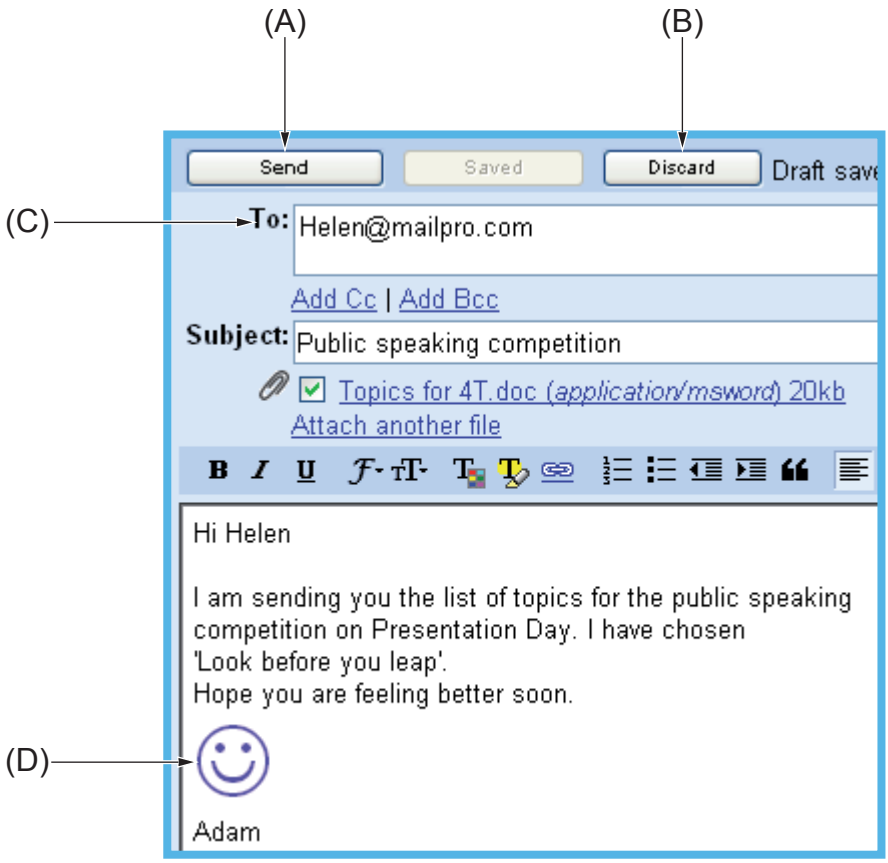

Where should Adam click so that the email is sent?

4. What is the Subject of Adam's email?

(A) Topics for 4T
(B) Presentation Day
(C) Look before you leap
(D) Public speaking competition

www.StudentBounty.com
Homework Help & Pastpapers

StudentBounty.com

5.

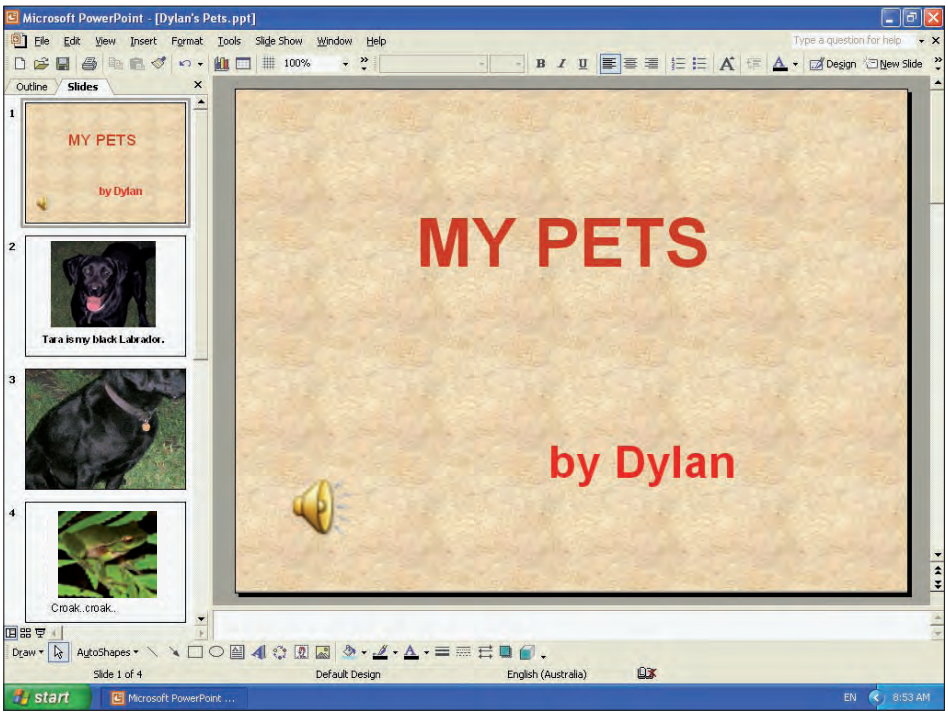

Dylan made a slideshow about his pets.

Dylan added some sounds to his slideshow.

On which of his slides does a sound file begin?

(A) 1 (B) 2 (C) 3 (D) 4

Use the following information to answer questions 6 and 7.

6. Jamie typed this sentence in a word processing document.

My birthday is January 20.

He then selected the whole sentence and clicked on **B** then **U**.

What did the sentence look like after he clicked on these two buttons?

(A) My birthday is January 20.

(B) My birthday is January 20.

(C) **My birthday is January 20.**

(D) **My birthday is January 20.**

www.StudentBounty.com
Homework Help & Pastpapers

StudentBounty.com

7. Jamie wants to change the colour of the text in his sentence.

Which tool must he use?

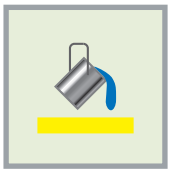

(A)

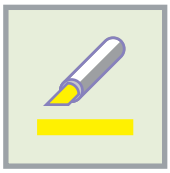

(B)

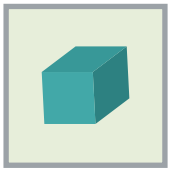

(C)

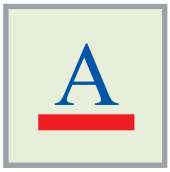

(D)

Use the following information to answer questions 8 and 9.

8. Luke created this spreadsheet.

	A	B	C	D	E	F	G
1	Eye colours of the students in 6P						
2		brown	blue	green	hazel	black	total
3	boys	4	4	3	2	3	16
4	girls	3	6	1	2	1	13
5							

Which cell is the active cell?

(A) A1 (B) A3 (C) G3 (D) G4

9. Which icon did Luke use to calculate the total number of girls in 6P?

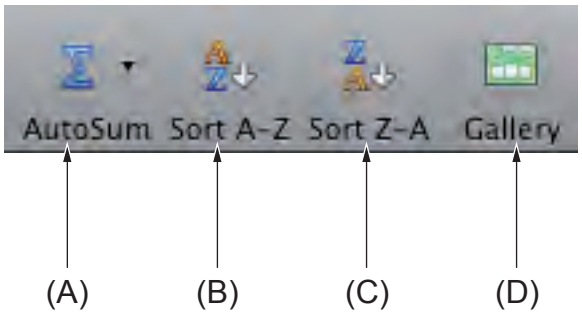

www.StudentBounty.com
Homework Help & Pastpapers

10.

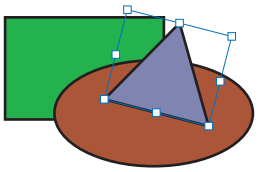

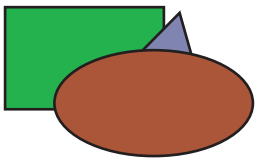

Sarah drew three shapes using the DRAW feature of a graphics program.

She wanted to change the way the shapes were arranged so she clicked on the triangle and chose a command from the Arrange menu.

The shapes now looked like this.

Which command did Sarah choose?

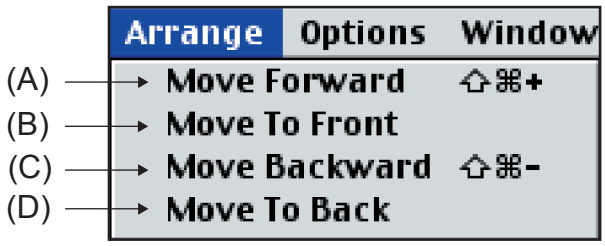

StudentBounty.com
www.StudentBounty.com
Homework Help & Pastpapers

THIS PAGE IS MEANT TO BE BLANK.

StudentBounty.com

www.StudentBounty.com
Homework Help & Pastpapers

StudentBounty.com

Acknowledgment

Copyright in this booklet is owned by Educational Assessment Australia, UNSW Global Pty Limited, unless otherwise indicated. Every effort has been made to trace and acknowledge copyright. Educational Assessment Australia apologises for any accidental infringement and welcomes information to redress the situation.

The following year levels should sit THIS Paper:

Australia	Year 4
Brunei	Primary 4
Indonesia	Year 5
Malaysia	Standard 4
New Zealand	Year 5
Pacific	Year 4
Singapore	Primary 3

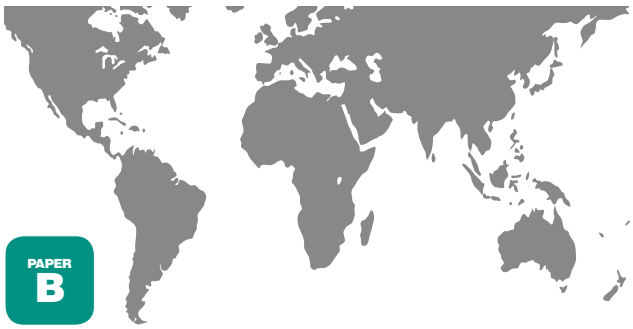

PAPER **B**

UNSW Global
THE UNIVERSITY OF NEW SOUTH WALES
SYDNEY • AUSTRALIA

Educational Assessment Australia
eaa.unsw.edu.au

© 2010 Educational Assessment Australia. EAA is an education group of UNSW Global Pty Limited, a not-for-profit provider of education, training and consulting services and a wholly owned enterprise of the University of New South Wales. ABN 62 086 418 582

www.StudentBounty.com
Homework Help & Pastpapers

PAPER **B** CS

ICAS International Competitions and Assessments for Schools

UNSW THE UNIVERSITY OF SYDNEY • AU

StudentBounty.com

HOW TO FILL OUT THIS SHEET:

USE 2B OR B PENCIL

- Rub out all mistakes completely.
- Print your details clearly in the boxes provided.
- Make sure you fill in only one oval in each column.

EXAMPLE 1: Debbie Bach

FIRST NAME: DEBBIE — LAST NAME: BACH

EXAMPLE 2: Chan Ai Beng

FIRST NAME: CHAN — LAST NAME: AI BENG

EXAMPLE 3: Jamal bin Abas

FIRST NAME: JAMAL BIN — LAST NAME: ABAS

FIRST NAME to appear on certificate

LAST NAME to appear on certificate

PRACTICE QUESTIONS

Are you male or female?

○ Male ○ Female

Does anyone in your home usually speak a language other than English?

○ Yes ○ No

School name: _____

DATE OF BIRTH

Day	Month	Year
0 0	0 0	0 0
1 1	1 1	1 1
2 2	2	2 2
3 3	3	3 3
4	4	4 4
5	5	5 5
6	6	6 6

CLASS (optional)

A K
B L
C M
D N
E O
F P
G Q

www.StudentBounty.com
Homework Help & Pastpapers

StudentBounty.com

TO ANSWER THE QUESTIONS

Example: Using a computer to type a report is an example of

(A) emailing.
(B) a calculation.
(C) word processing.
(D) a computer game.

The answer is word processing, so you would fill in the oval Ⓒ, as shown.

Ⓐ Ⓑ ● Ⓓ

USE 2B OR B PENCIL

START

1	Ⓐ	Ⓑ	Ⓒ	Ⓓ
2	Ⓐ	Ⓑ	Ⓒ	Ⓓ
3	Ⓐ	Ⓑ	Ⓒ	Ⓓ
4	Ⓐ	Ⓑ	Ⓒ	Ⓓ
5	Ⓐ	Ⓑ	Ⓒ	Ⓓ
6	Ⓐ	Ⓑ	Ⓒ	Ⓓ
7	Ⓐ	Ⓑ	Ⓒ	Ⓓ
8	Ⓐ	Ⓑ	Ⓒ	Ⓓ
9	Ⓐ	Ⓑ	Ⓒ	Ⓓ
10	Ⓐ	Ⓑ	Ⓒ	Ⓓ

PAPER

International

www.StudentBounty.com
Homework Help & Pastpapers

QUESTION	KEY	DESCRIPTION OF SKILL	AREA	LEVEL OF DIFFICULTY
1	D	identify the 'print' icon	1	Easy
2	D	differentiate between hardware and software	1	Easy
3	A	understand how to send an email	4	Easy
4	D	identify the subject of an email	4	Easy
5	A	identify the 'sound file' icon on a multimedia presentation slide	3	Medium
6	C	understand the use of 'bold' and 'underline' in a word processing program	2	Medium
7	D	identify the 'font color' icon in a word processing program	2	Medium
8	C	identify the active cell in a spreadsheet	5	Medium/Hard
9	A	identify the AutoSum icon in a spreadsheet	5	Hard
10	C	understand the 'arrange' function in a drawing menu	3	Hard

LEGEND

Area refers to the particular curriculum area or strand assessed by the question.

1. General Skills

2. Word Processing

3. Graphics/Multimedia

4. Internet/Email

5. Spreadsheets/Databases

Level of difficulty refers to the expected level of difficulty for the question.

Easy	more than 70% of candidates will choose the correct option
Medium	about 50–70% of candidates will choose the correct option
Medium/Hard	about 30–50% of candidates will choose the correct option
Hard	less than 30% of candidates will choose the correct option

StudentBounty.com
www.StudentBounty.com
Homework Help & Pastpapers