General Certificate of Education
June 2006
Advanced Subsidiary Examination

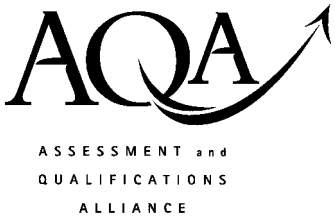


**ECONOMICS** **ECN2/1**
**Unit 2 Part 1 Objective Test: The National Economy**

Friday 9 June 2006 1.30 pm to 2.30 pm

**For this paper you must have:**
- an objective test answer sheet
- a black ball-point pen
- the question paper for Part 2 (ECN2/2)

You may use a calculator.

Time allowed: the total time for papers ECN2/1 and ECN2/2 together is 1 hour

**Instructions**
- Use a black ball-point pen. Do **not** use pencil.
- Answer **all** questions.
- For each question there are four alternative responses. When you have selected the response which you think is the best answer to a question, mark this response on your objective test answer sheet. If you wish to change your answer to a question, follow the instructions on your objective test answer sheet.
- Do all rough work in this book, **not** on your answer sheet.

**Information**
- The maximum mark for this paper is 15 marks.
- Each question carries one mark. No deductions will be made for wrong answers.

**Advice**
- You are advised to spend no more than 15 minutes on paper ECN2/1.
- You should not spend too long on any question. If you have time at the end, go back and answer any question you missed out.

## OBJECTIVE TEST QUESTIONS

You are advised to spend no more than 15 minutes on these questions.

Each question is followed by four responses, **A**, **B**, **C** and **D**.
For each question select the best response and mark its letter on the answer sheet provided.

**1** The position of an economy's long run aggregate supply curve is determined by the

**A** rate of inflation in the economy.

**B** productive capacity of the economy.

**C** level of aggregate demand in the economy.

**D** level of wages in the economy.

**2** Economic growth is best defined as

**A** an increase in short run aggregate supply.

**B** fluctuations in the level of real national output.

**C** growth in the productive potential of the economy.

**D** a movement to the right within the production possibility boundary of the economy.

**3** Which one of the following is most likely to lead to an increase in aggregate demand? An increase in

**A** savings.

**B** imports.

**C** government tax revenue.

**D** investment.

**4** The table below indicates the unemployment rate and inflation rate for an economy between 2000 and 2002.

| | **Unemployment rate (%)** | **Inflation rate (%)** |
|---|---|---|
| 2000 | 4.2 | 1.5 |
| 2001 | 3.7 | 3.0 |
| 2002 | 3.3 | 1.8 |

Which one of the following can be deduced from the data?

**A** Employment rose between 2000 and 2002.

**B** Prices fell between 2001 and 2002.

**C** There was an inverse relationship between inflation and unemployment throughout the period.

**D** The value of money fell throughout the period.

**5** A rise in the general level of interest rates is most likely to cause a fall in the

**A** savings ratio.

**B** level of investment.

**C** level of unemployment.

**D** exchange rate.

**6** When the economy is operating at full employment, which one of the following will be most effective in reducing inflation in the short run?

**A** Reducing imports

**B** Increasing investment

**C** Increasing savings

**D** Reducing taxes on income

**7**

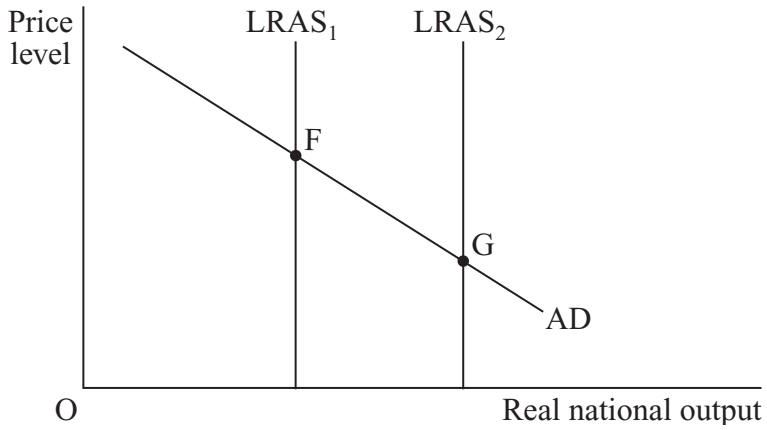

The diagram below shows aggregate demand and supply curves for the UK economy.

The move of the economy from equilibrium at F to G could be explained by an increase in

**A** the level of taxation.

**B** the level of interest rates.

**C** government expenditure on education and training.

**D** the level of welfare benefits.

**8** An increase in the exchange rate is most likely to contribute to

**A** an increase in the volume of exports.

**B** an increase in the price of imports.

**C** a reduction in unemployment.

**D** a reduction in the rate of inflation.

**9** A rise in investment is likely to

**A** reduce aggregate demand and reduce productive capacity.

**B** reduce aggregate demand and increase productive capacity.

**C** increase aggregate demand and reduce productive capacity.

**D** increase aggregate demand and increase productive capacity.

**10**

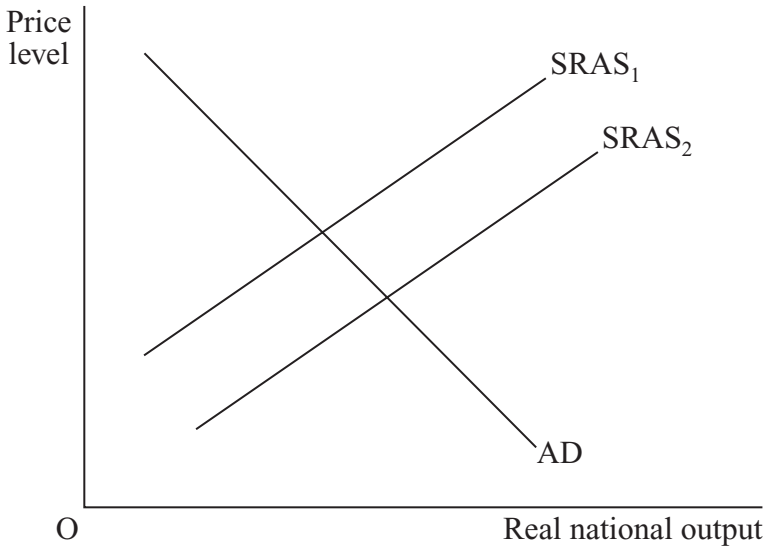

The diagram below shows the aggregate demand and aggregate supply curves for an economy in the short run.

The shift of the aggregate supply curve from $SRAS_1$ to $SRAS_2$ could have been caused by

**A** a decrease in oil prices.

**B** an increase in employment.

**C** a decrease in the availability of credit.

**D** an increase in business costs.

**11** All other things being equal, which one of the following is most likely to reduce a balance of payments deficit on current account? An increase in

**A** the price level

**B** government spending

**C** income tax

**D** the money supply

**12** All other things being equal, an initial increase in aggregate investment expenditure will lead to an even larger increase in national income. This statement refers to

**A** an increase in the savings ratio.

**B** the multiplier process.

**C** the use of fiscal policy.

**D** the economy's underlying trend rate of growth.

**13**

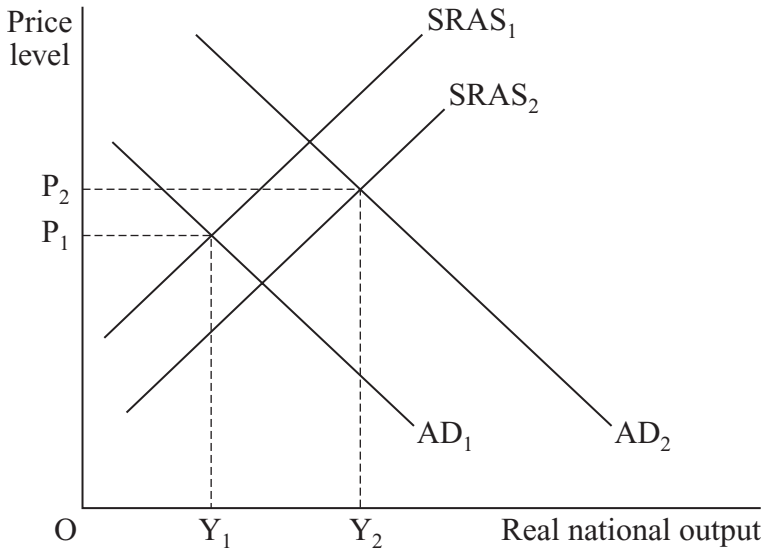

The diagram below shows an economy initially in equilibrium producing an output of $Y_1$ at a price level of $P_1$.

Which one of the following is likely to have increased the equilibrium level of output from $Y_1$ to $Y_2$ and the price level from $P_1$ to $P_2$?

**A** A cut in taxation and a fall in raw material prices

**B** A cut in taxation and a rise in raw material prices

**C** An increase in taxation and a fall in raw material prices

**D** An increase in taxation and a rise in raw material prices

**14** All other things being equal, a government would be undertaking a contractionary fiscal policy if it reduced

**A** government expenditure.

**B** interest rates.

**C** taxation.

**D** the exchange rate.

**15** All other things being equal, demand pull inflation is most likely to result from an increase in

**A** the level of interest rates.

**B** government spending.

**C** the rate of income tax.

**D** the cost of imported raw materials.

**QUESTION 15 IS THE LAST QUESTION IN THE PAPER**

**On your answer sheet ignore rows 16 to 60**

**END OF TEST**

**There are no questions printed on this page**

Copyright © 2006 AQA and its licensors. All rights reserved.